KINDERGARTEN
WORKBOOK 1

Addition

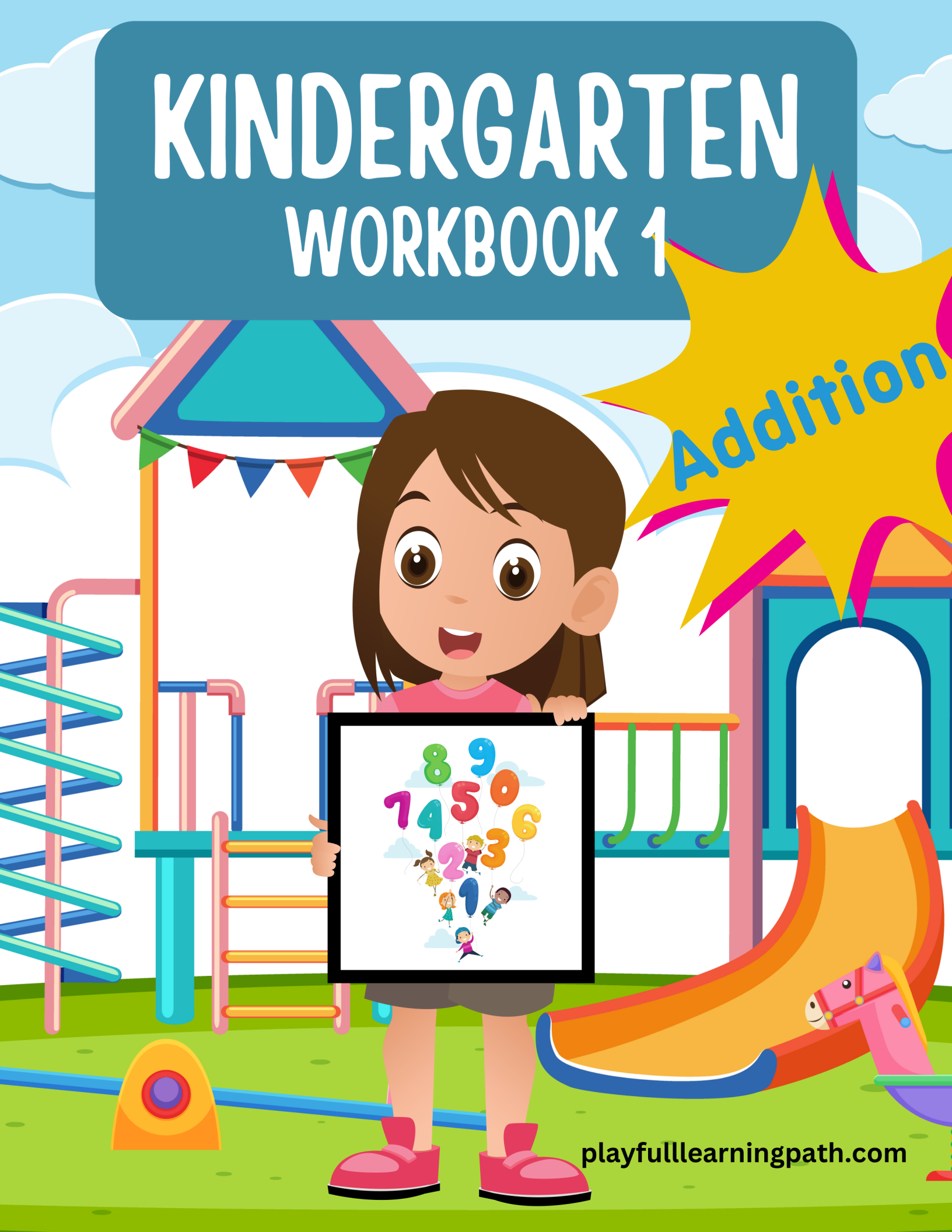

playfulllearningpath.com

Numbers

ONE	1	SIX	6
TWO	2	SEVEN	7
THREE	3	EIGHT	8
FOUR	4	NINE	9
FIVE	5	TEN	10

playfulllearningpath.com

Numbers Tracing Worksheet

Trace the numbers below.

0 0 0 0 0

1 1 1 1 1

2 2 2 2 2

3 3 3 3 3

4 4 4 4 4

Numbers Tracing Worksheet

Trace the numbers below.

5 5 5 5 5

6 6 6 6 6

7 7 7 7 7

8 8 8 8 8

9 9 9 9 9

NUMBERS TRACING

Name : ..... Date : .....

0 zero	0 0 0 0 0
1 one	1 1 1 1 1 1
2 two	2 2 2 2 2
3 three	3 3 3 3 3 3
4 four	4 4 4 4 4 4
5 five	5 5 5 5 5 5
6 six	6 6 6 6 6 6
7 seven	7 7 7 7 7 7
8 eight	8 8 8 8 8 8
9 nine	9 9 9 9 9 9
10 ten	10 10 10

Name: _____

Number Sequence

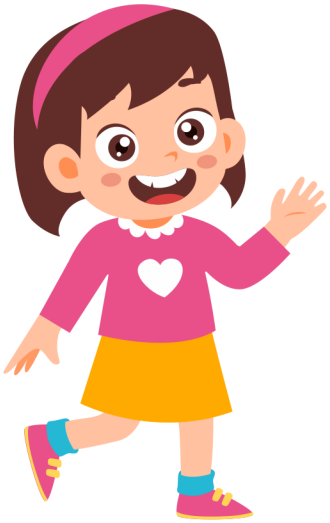

Write the missing number.

1

4

7

10

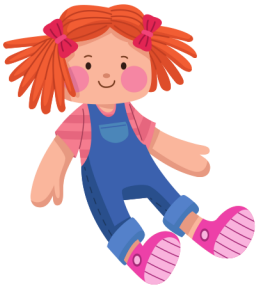

Name: _____

Number Sequence

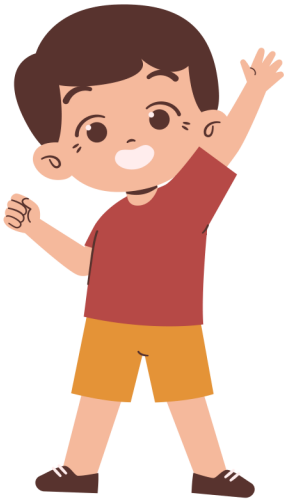

Write the missing number.

2

5

8

10

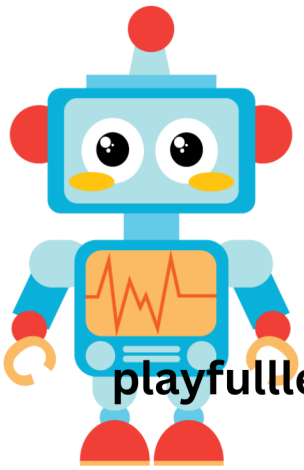

playfulllearningpath.com

Number Chart

1 ONE	2 TWO	3 THREE	4 FOUR
5 FIVE	6 SIX	7 SEVEN	8 EIGHT
9 NINE	10 TEN	11 ELEVEN	12 TWELVE
13 THIRTEEN	14 FOURTEEN	15 FIFTEEN	16 SIXTEEN
17 SEVENTEEN	18 EIGHTEEN	19 NINETEEN	20 TWENTY

playfulllearningpath.com

Butterfly Color by Number

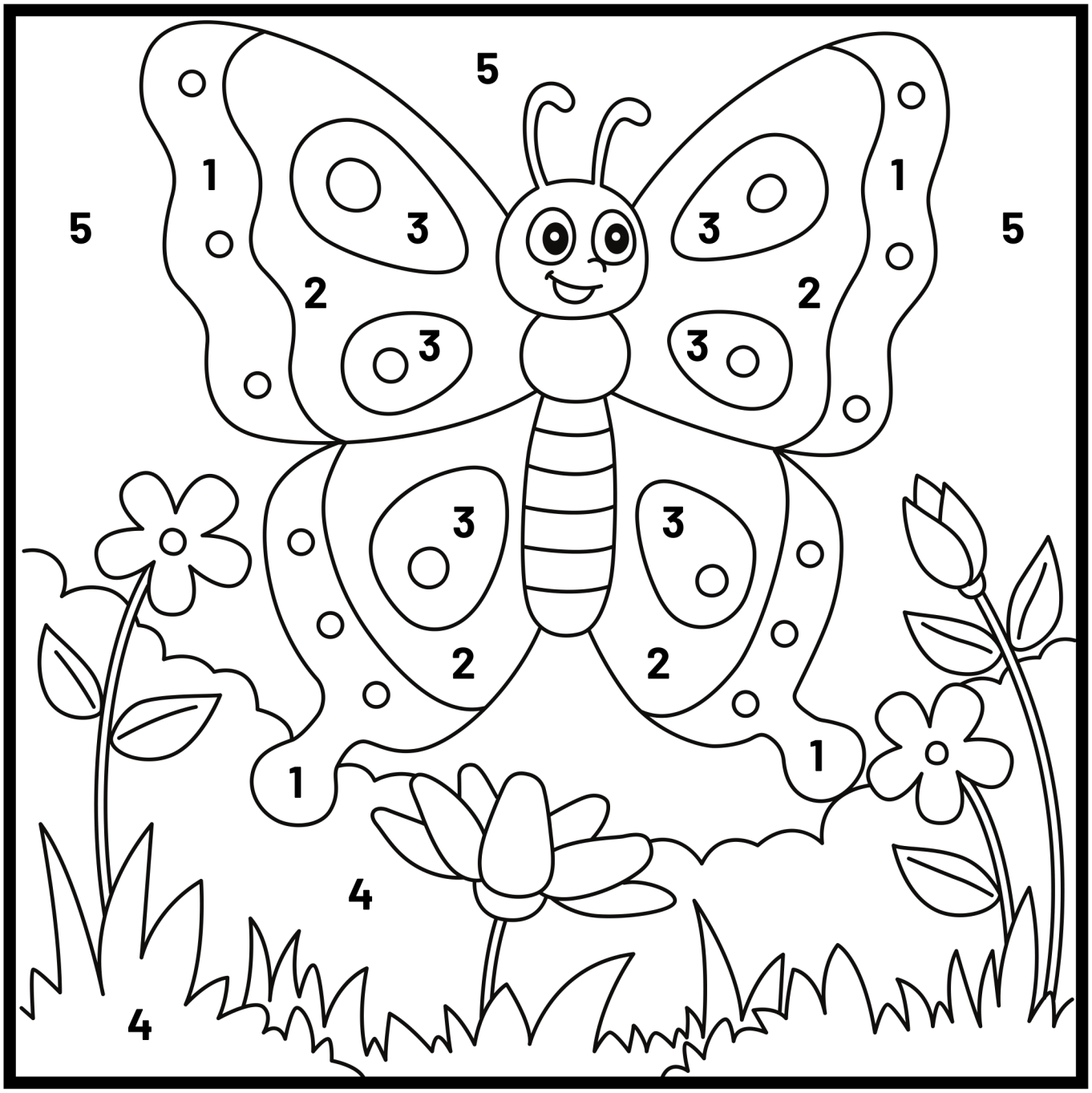

Use the key at the bottom of the page to color the picture.

1. pink 2. dark blue 3. yellow
4. green 5. blue

Name _____ Date _____

NUMBER ORDER

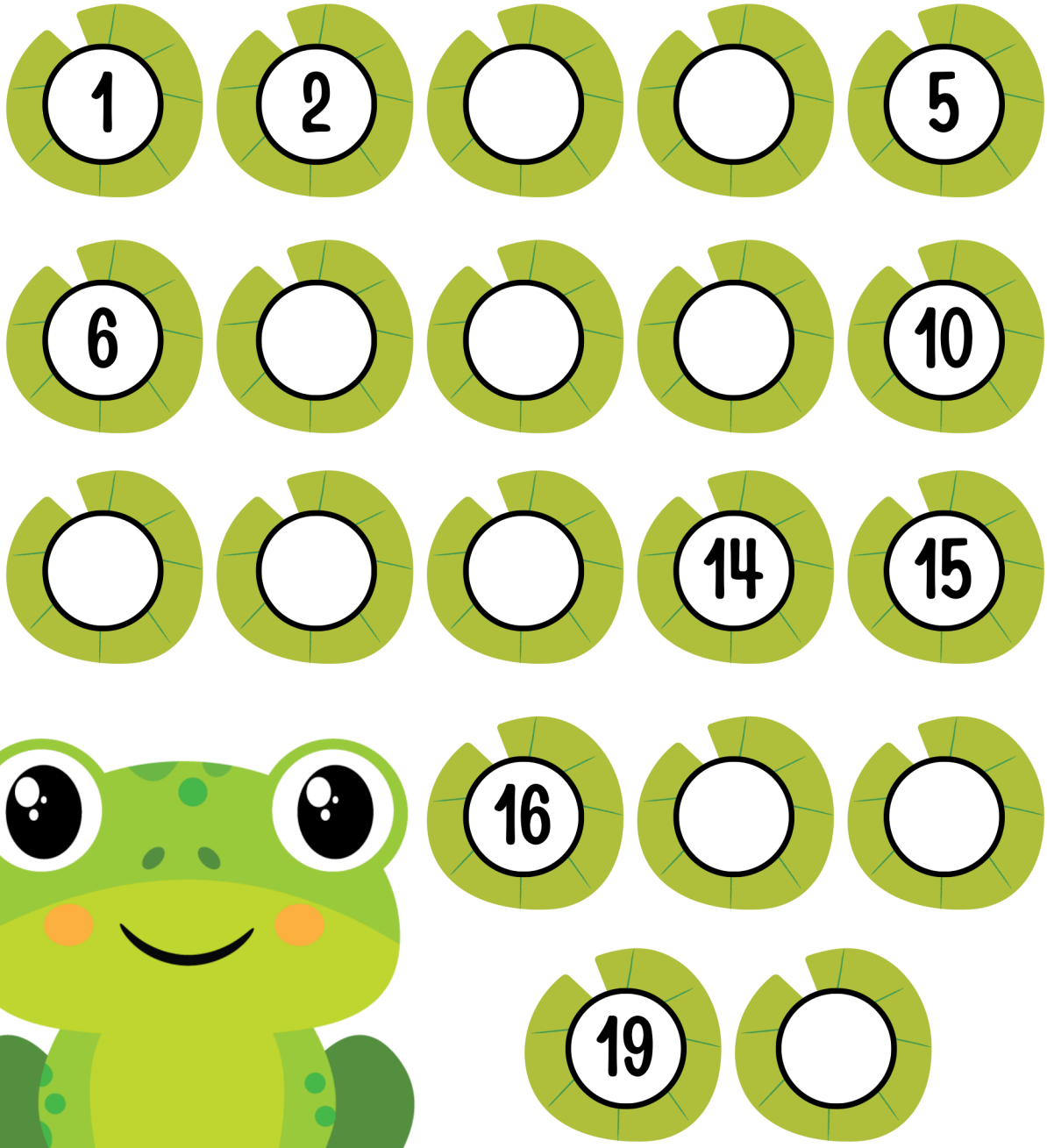

Fill in the missing number in the sequence.

Name _____ Date _____

NUMBER ORDER

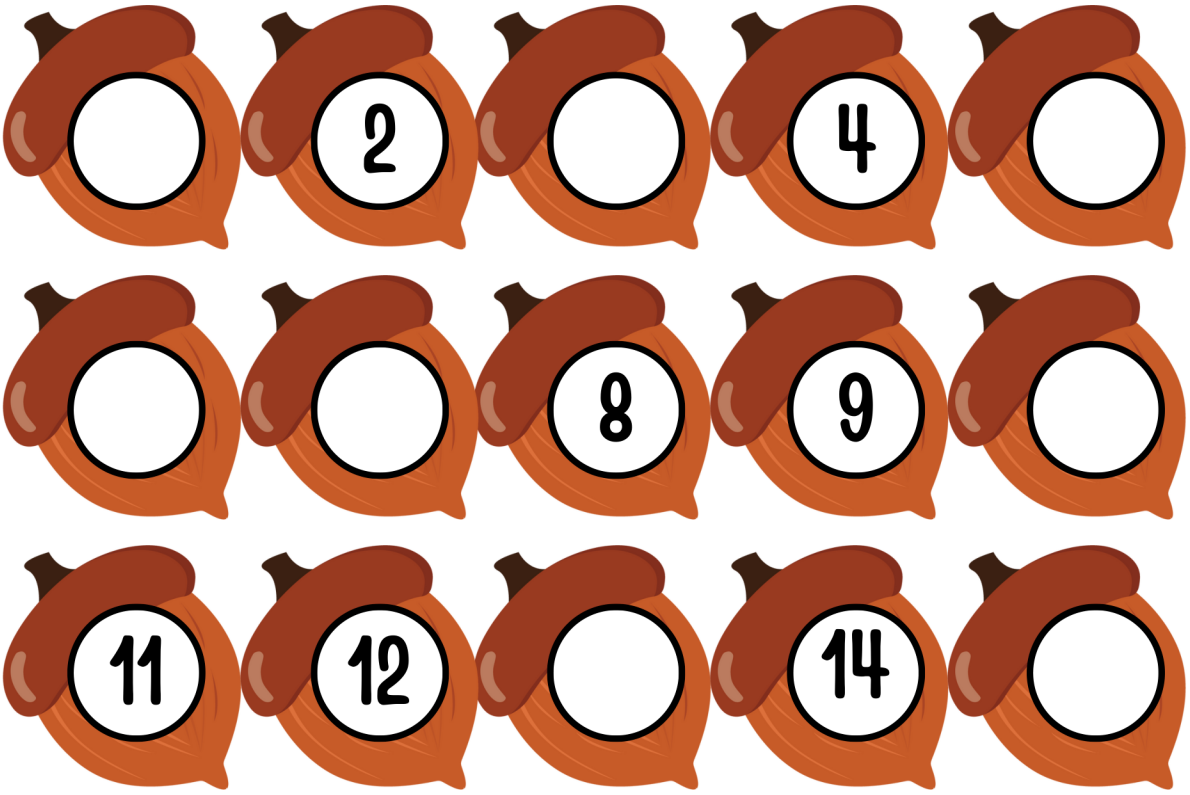

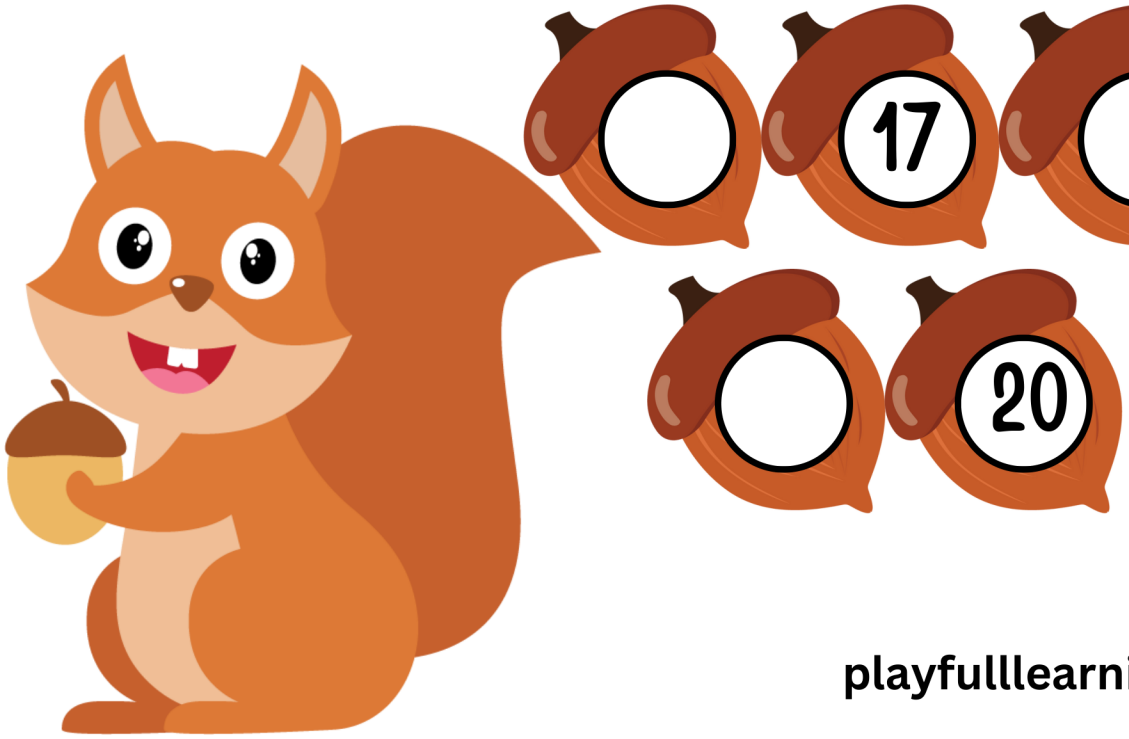

Fill in the missing number in the sequence.

Name _____ Date _____

NUMBER ORDER

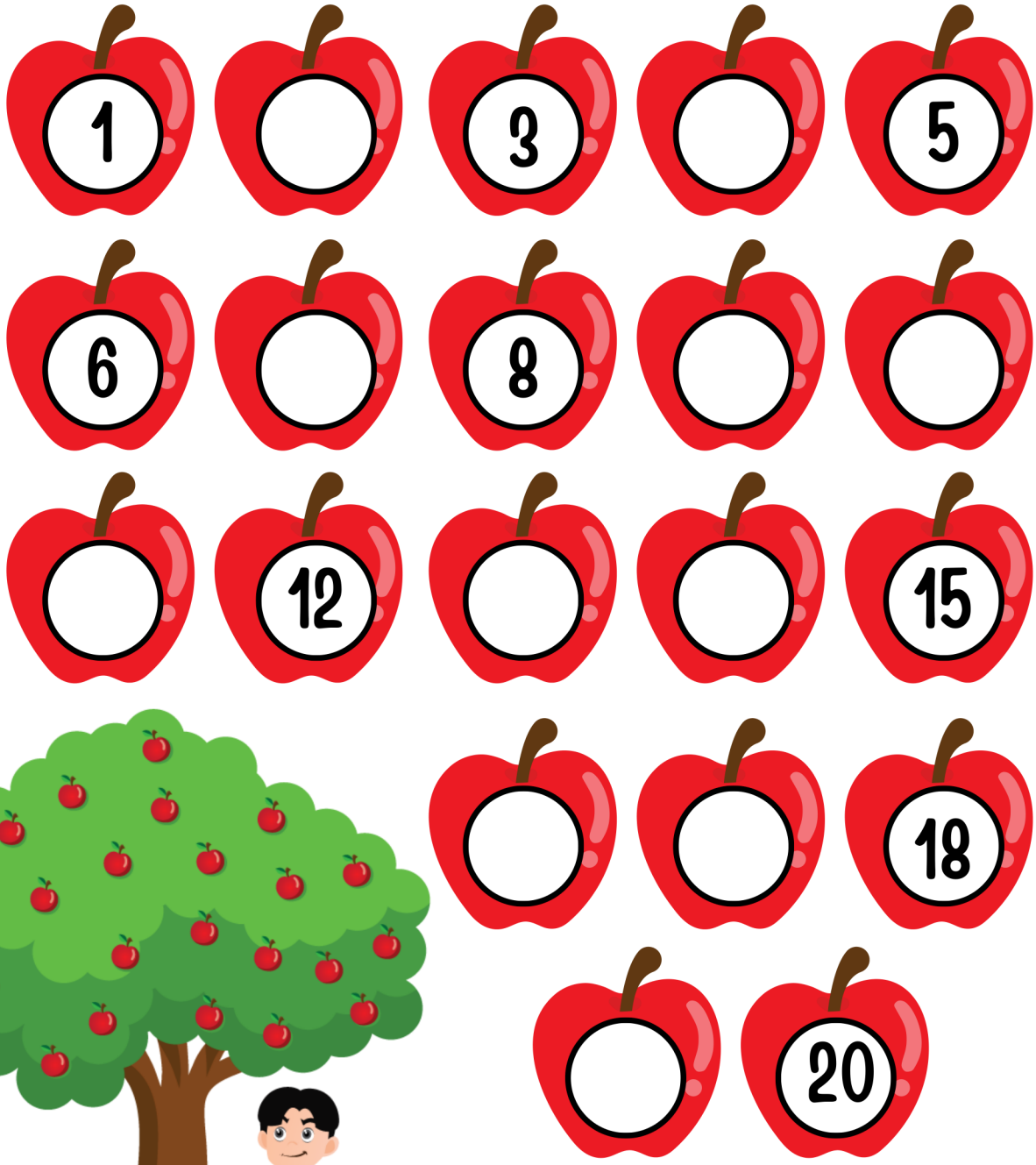

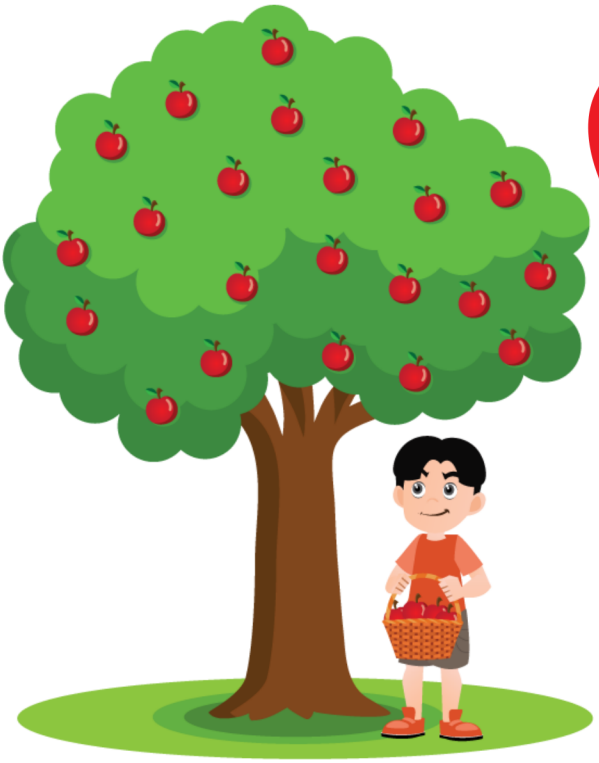

Fill in the missing number in the sequence.

Name: _____

Let's Count!

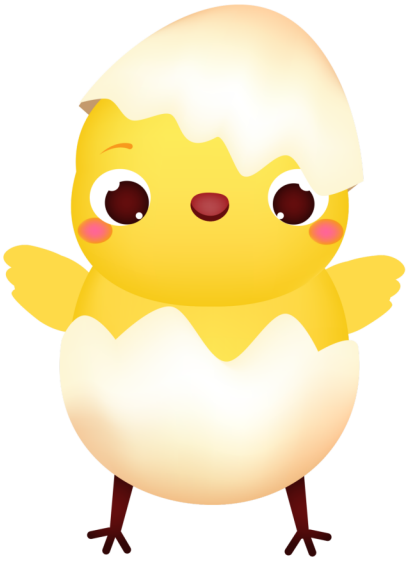

Write the missing number on the empty eggs.

1		3		
	7			10
		13		
		16		18
			19	

Color by Addition

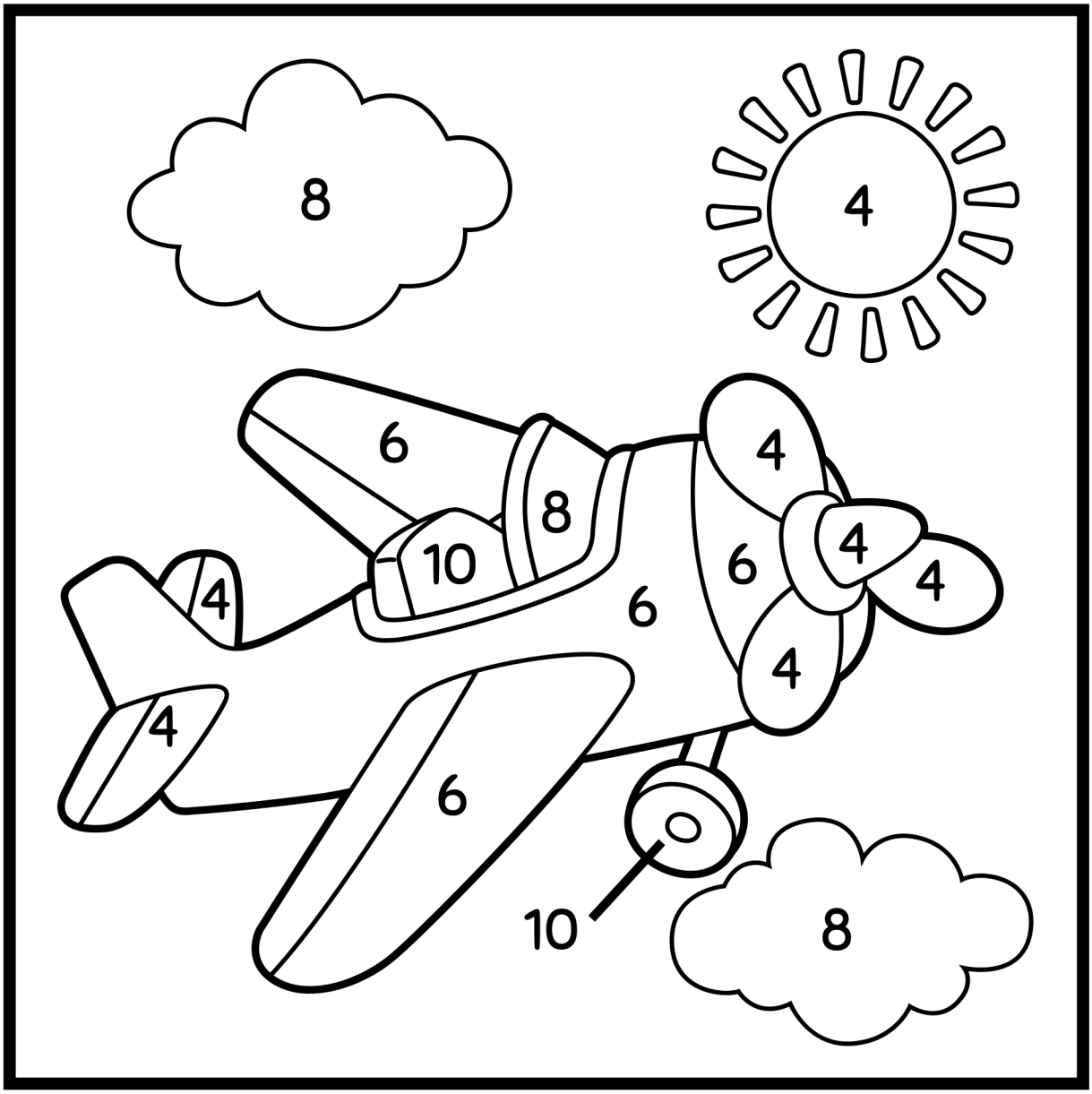

Use the key at the bottom of the page to color the picture.

7+3

4+2

6+2

3+1

Name: _____ Date: _____

How many?

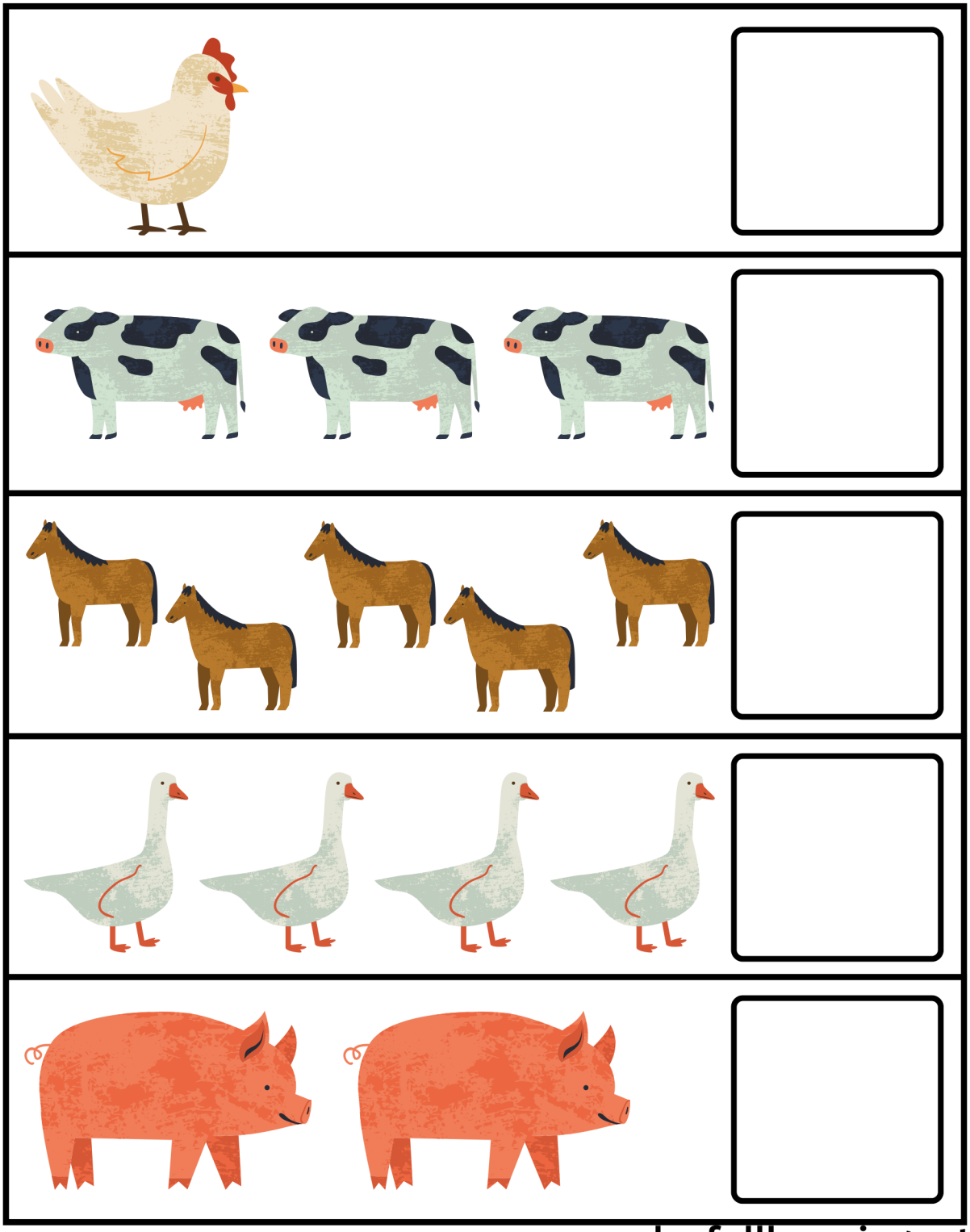

Count the farm animals and write the numbers (1-5) in the boxes.

playfulllearningpath.com

Name: _____ Date: _____

How many?

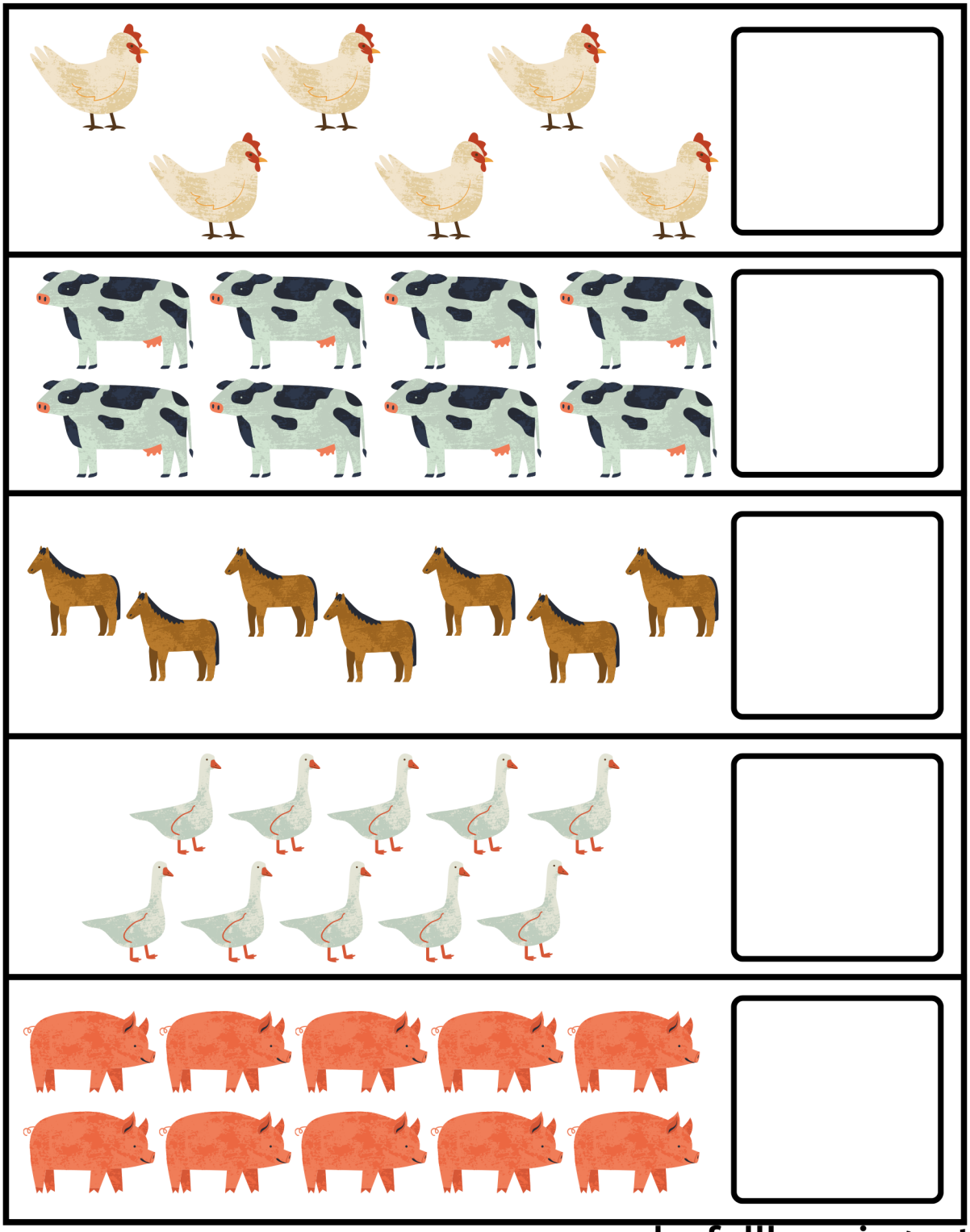

Count the farm animals and write the numbers (6-10) in the boxes.

playfulllearningpath.com

Name: _____ Date: _____

How many?

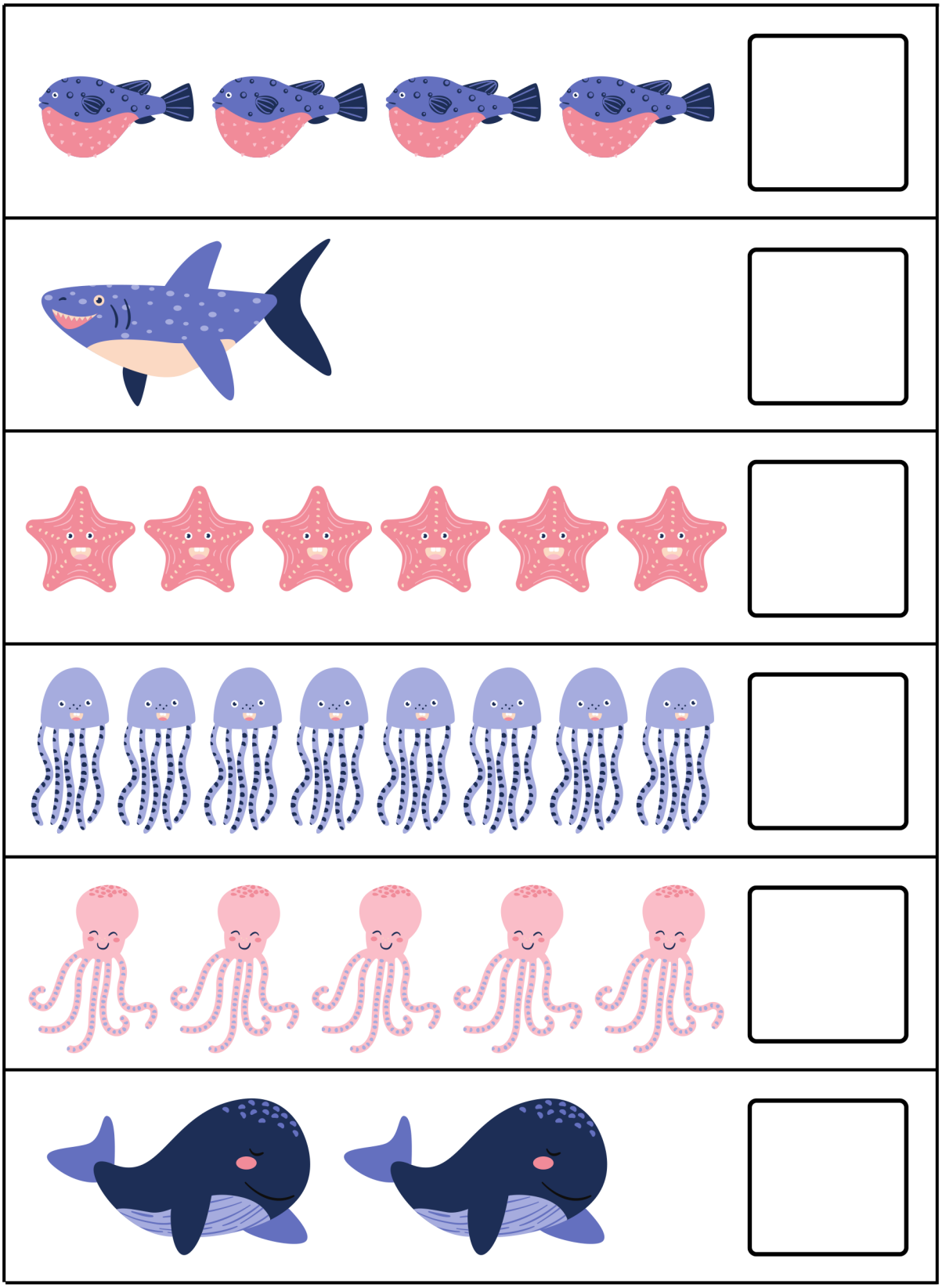

Count the ocean animals and write the numbers (1-10) in the boxes.

Name : ..... Class : .....

Trace and Match

Match the correct number of shape to their numerals and trace the number.

1 • •

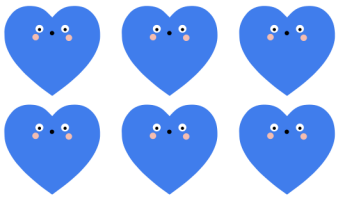

2 • •

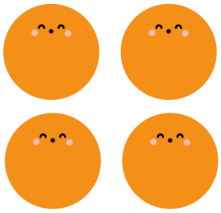

3 • •

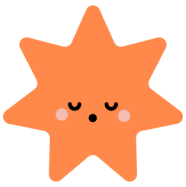

4 • •

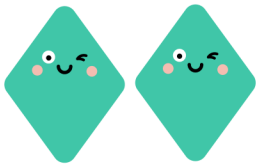

5 • •

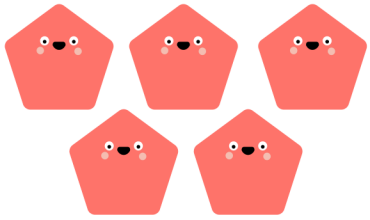

6 • •

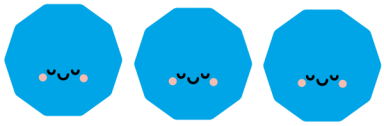

Name: _____

Let's Count

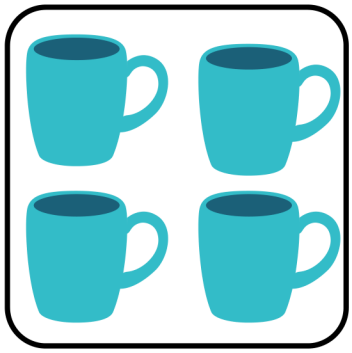

Count the pictures in the box. Match the numbers.

•

• 2

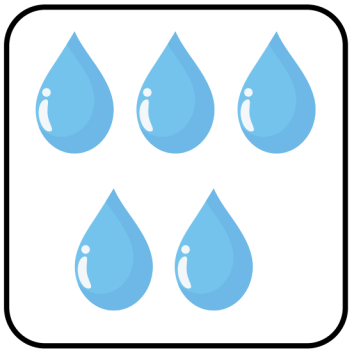

•

• 3

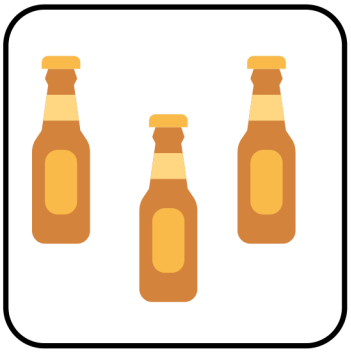

•

• 4

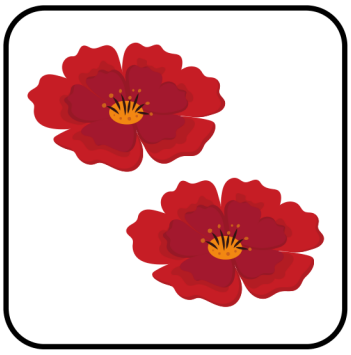

•

• 5

Name:

Count and Match

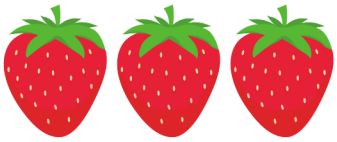

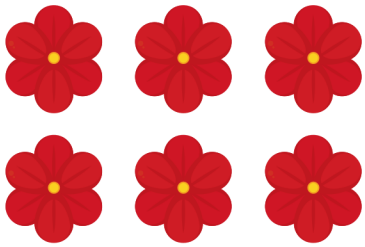

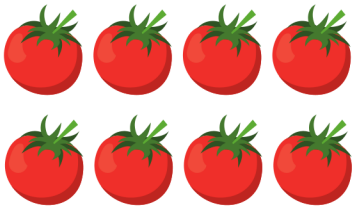

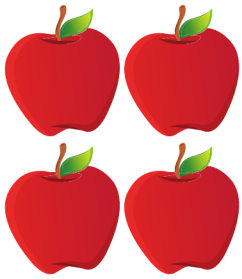

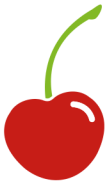

Count the objects and draw a line to match with the correct number.

6

4

1

3

8

playfulllearningpath.com

Name: _____ Date: _____

How many?

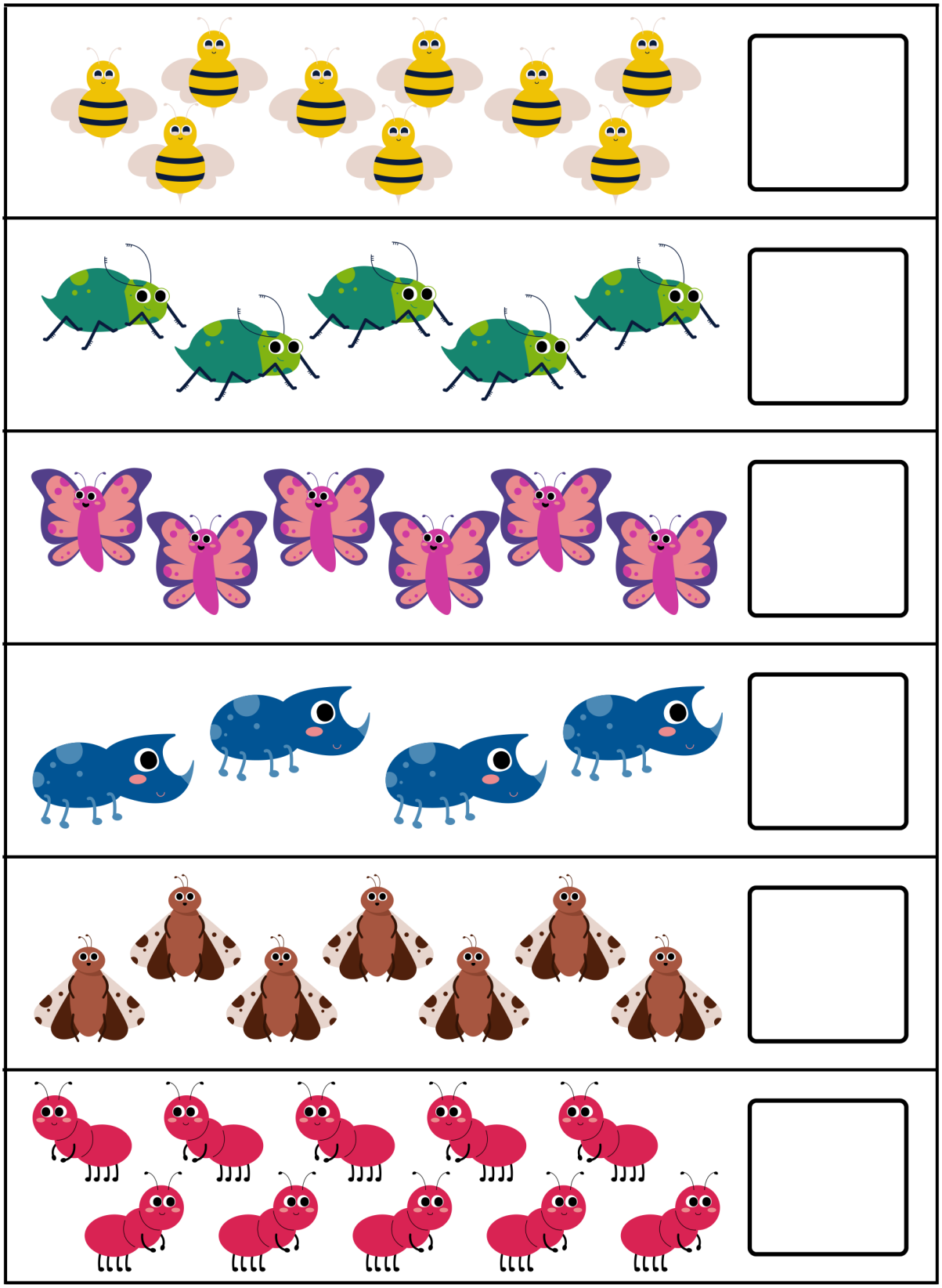

Count the bugs and write the numbers (1–10) in the boxes.

Name: _____ Date: _____

How many?

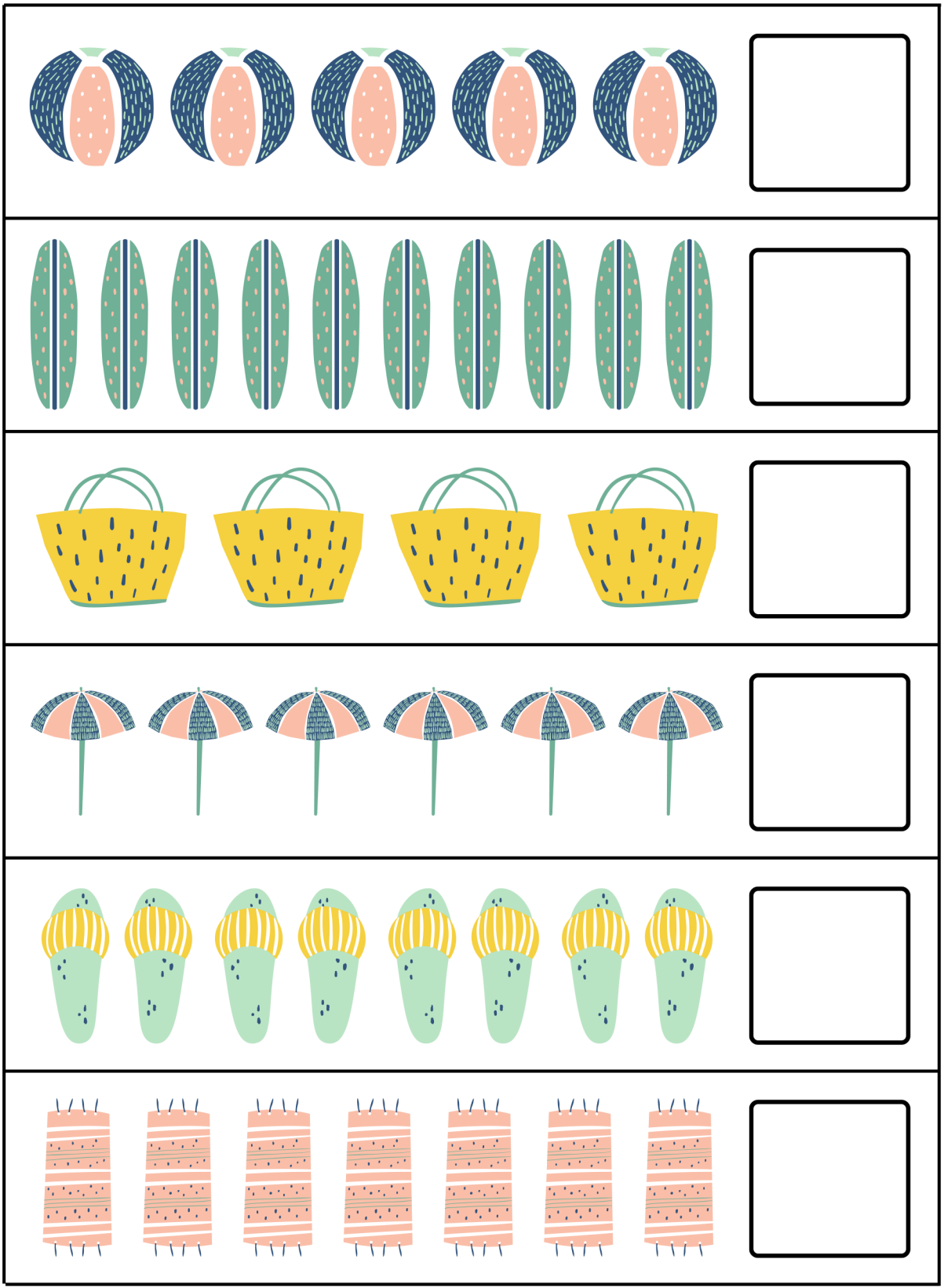

Count the summer objects and write the numbers (1-10) in the boxes.

Name: _____ Class: _____

Count and Match

Circle the correct number of images

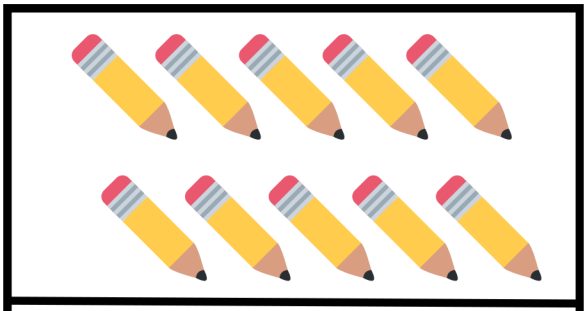

4 7 10

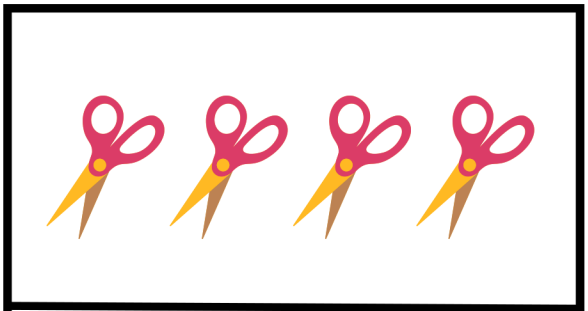

4 6 8

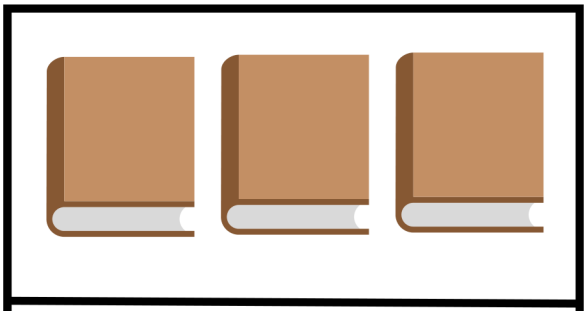

5 3 9

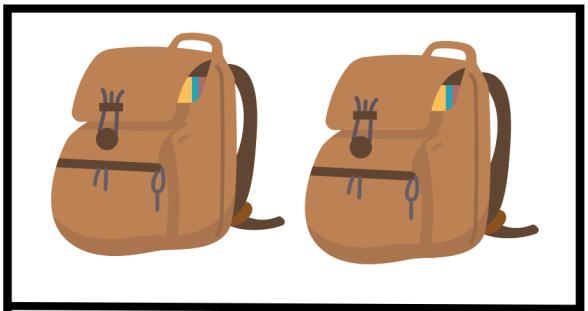

0 1 2

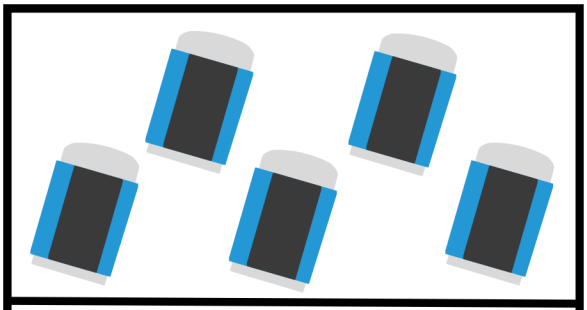

2 9 5

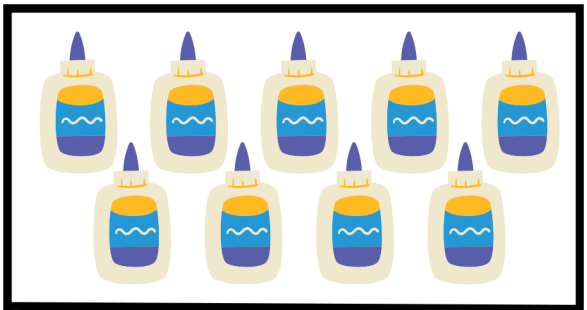

9 5 8

Count and Color

Count the objects and color the correct number.

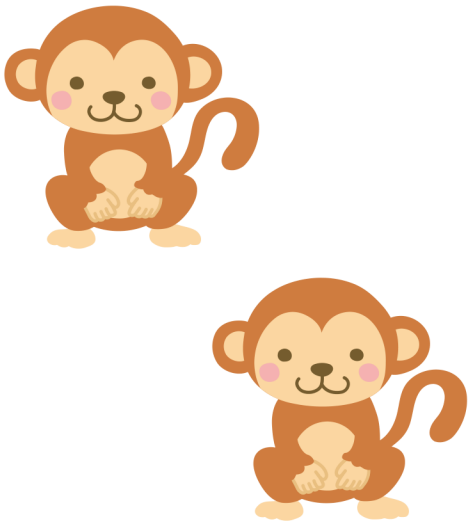	1 2 3	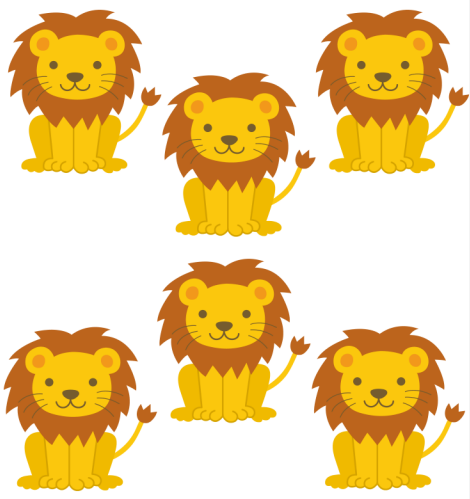	6 7 8
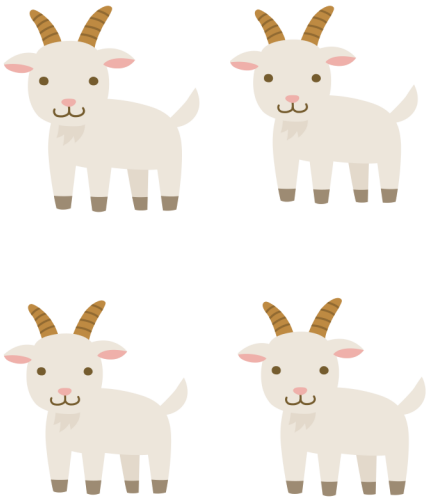	3 4 5	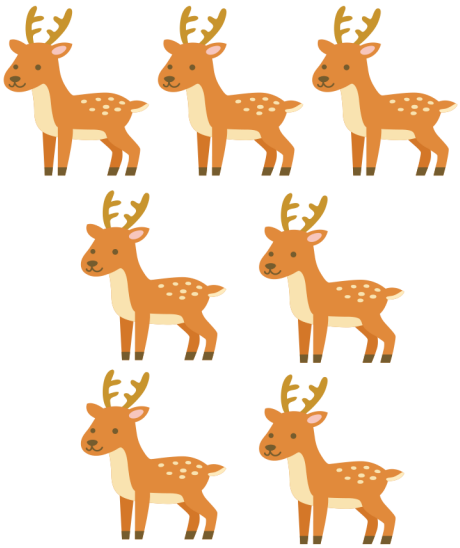	7 8 9
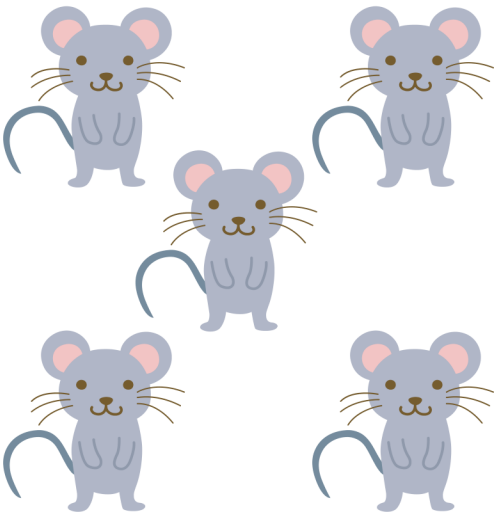	4 5 6	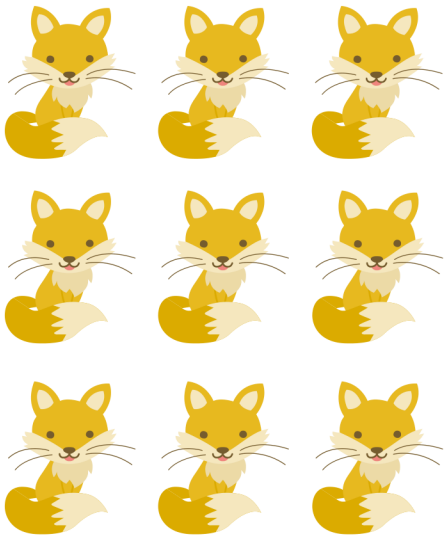	8 9 10

Name: _____ Date: _____

LET'S COUNT ANIMALS!

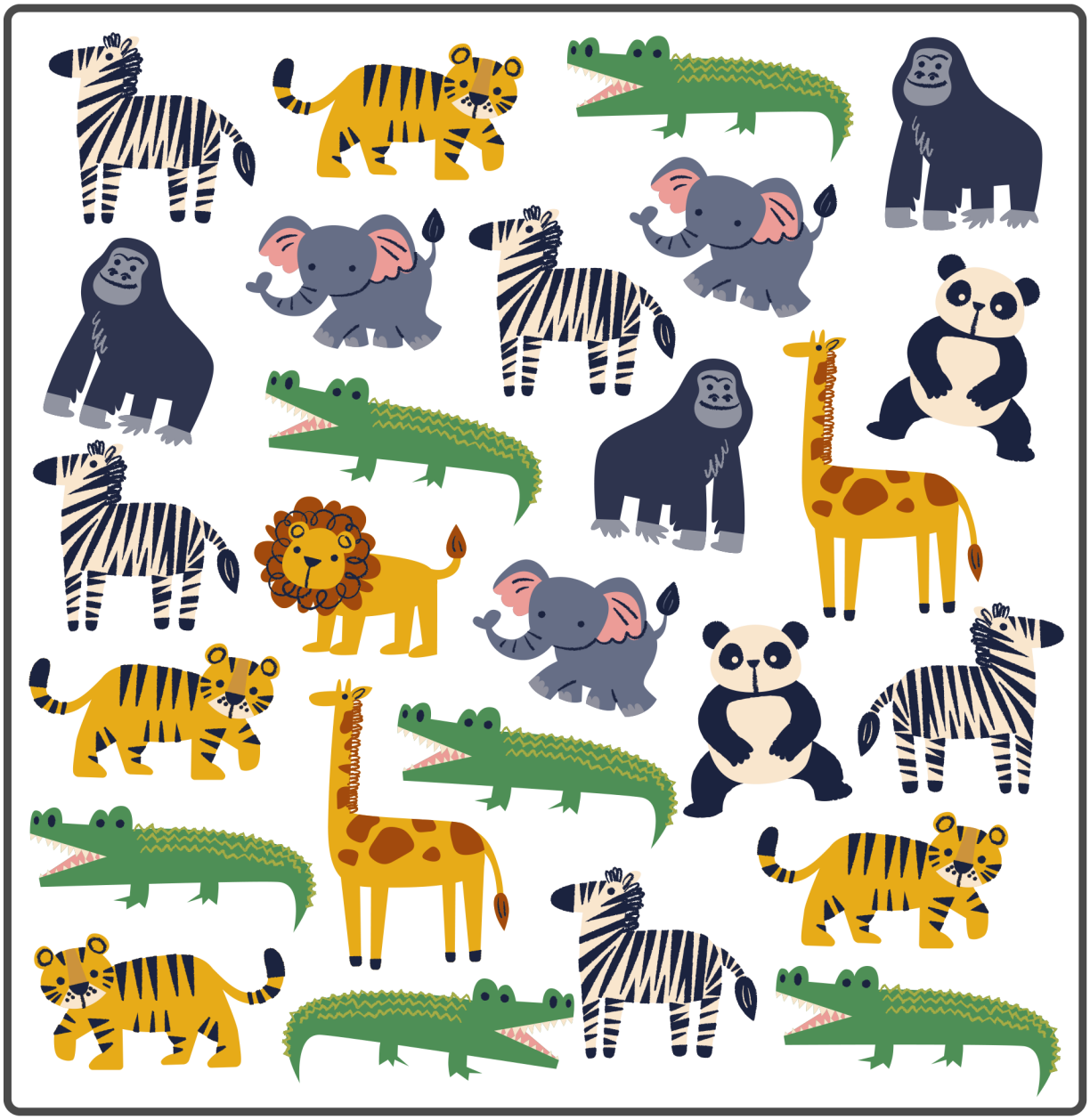

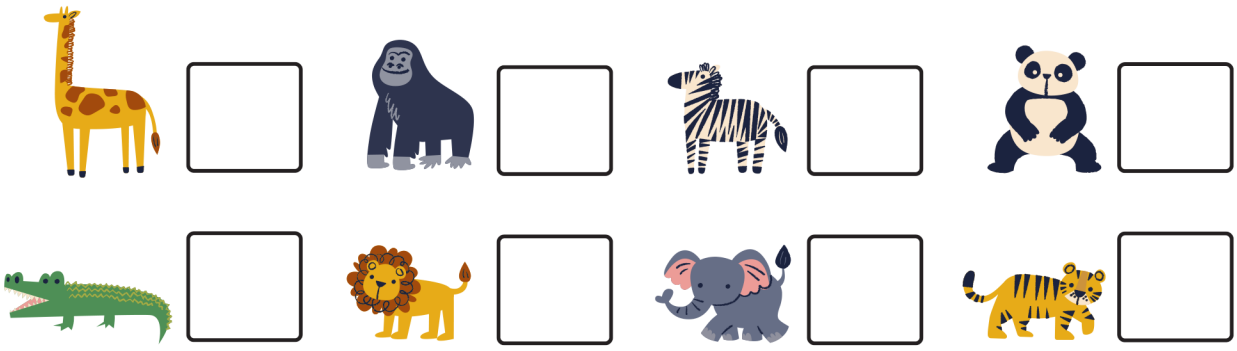

Count and write your answers in the chart below

playfulllearningpath.com

Name: _____ Date: _____

LET'S COUNT PETS!

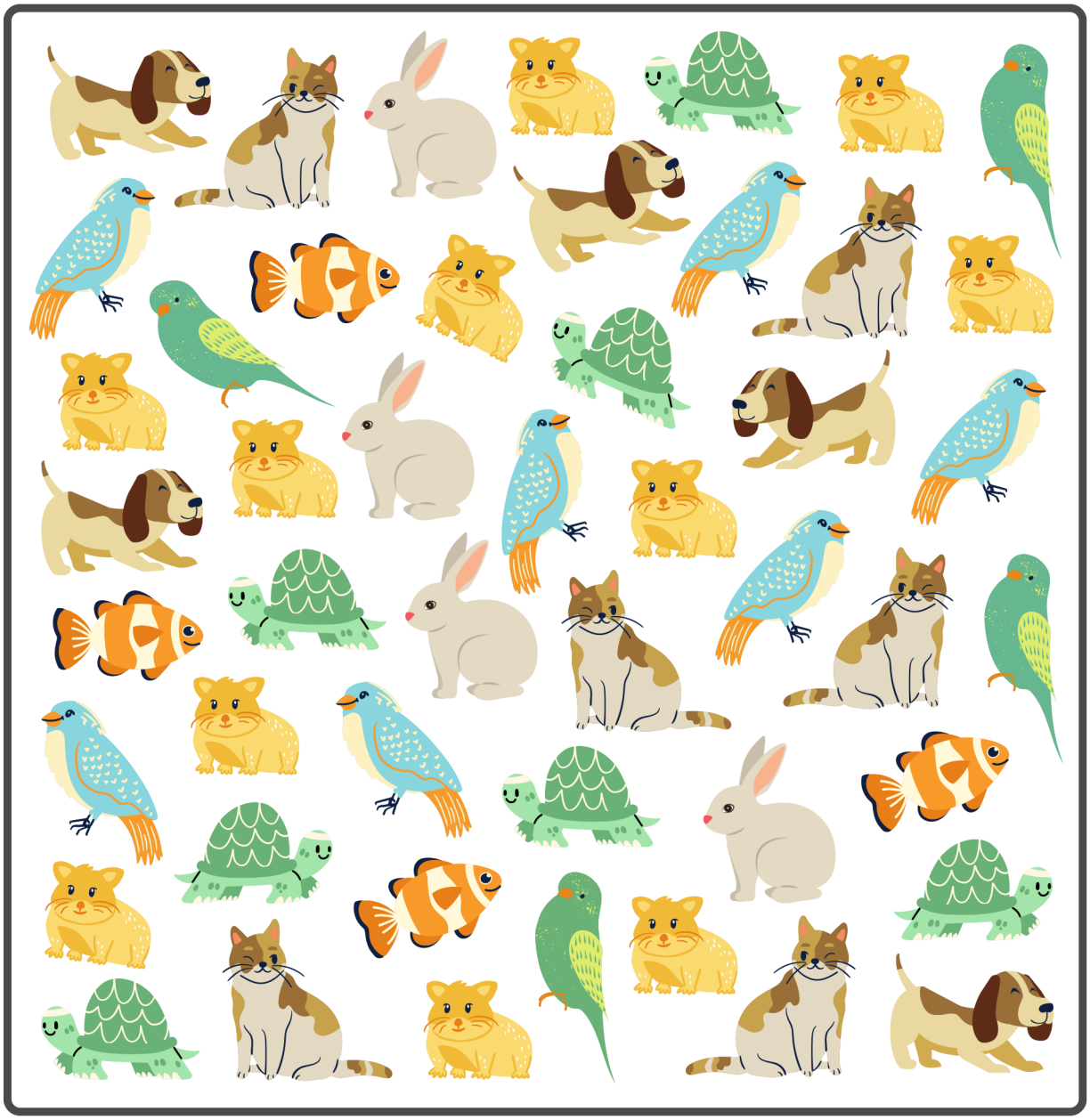

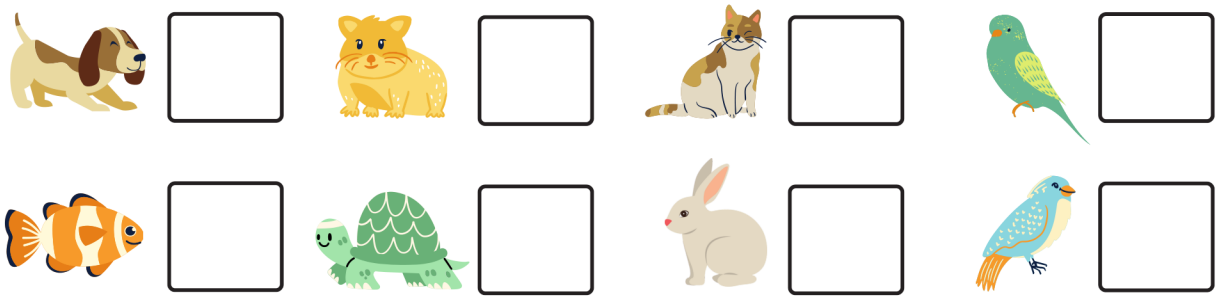

Count and write your answers in the chart below

playfulllearningpath.com

Name: _____ Date: _____

LET'S COUNT SHAPES!

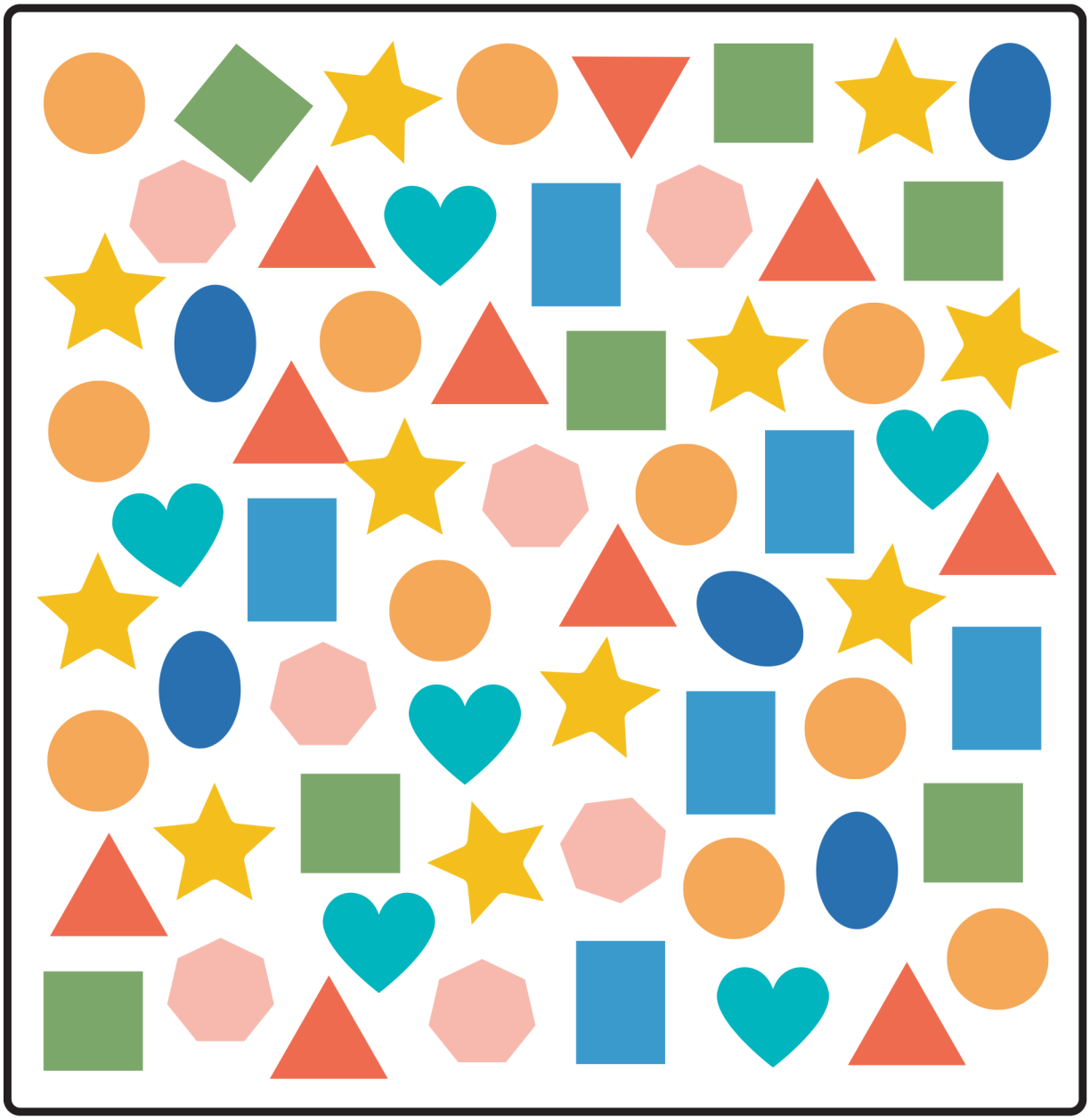

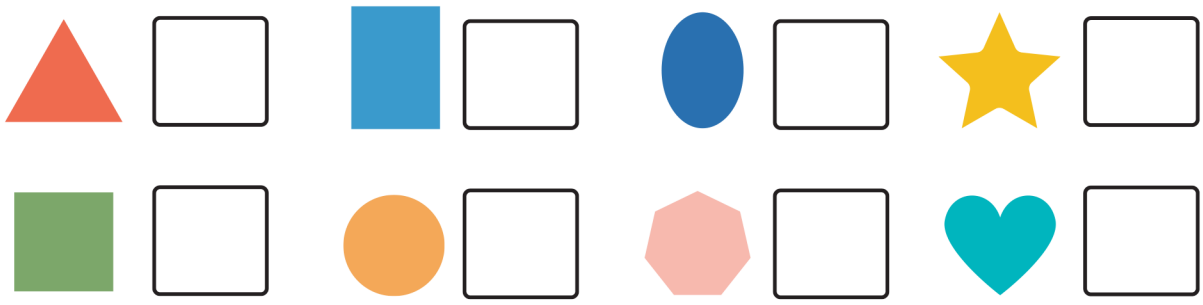

Count and write your answers in the chart below

playfulllearningpath.com

Name: _____ Date: _____

LET'S COUNT FRUITS!

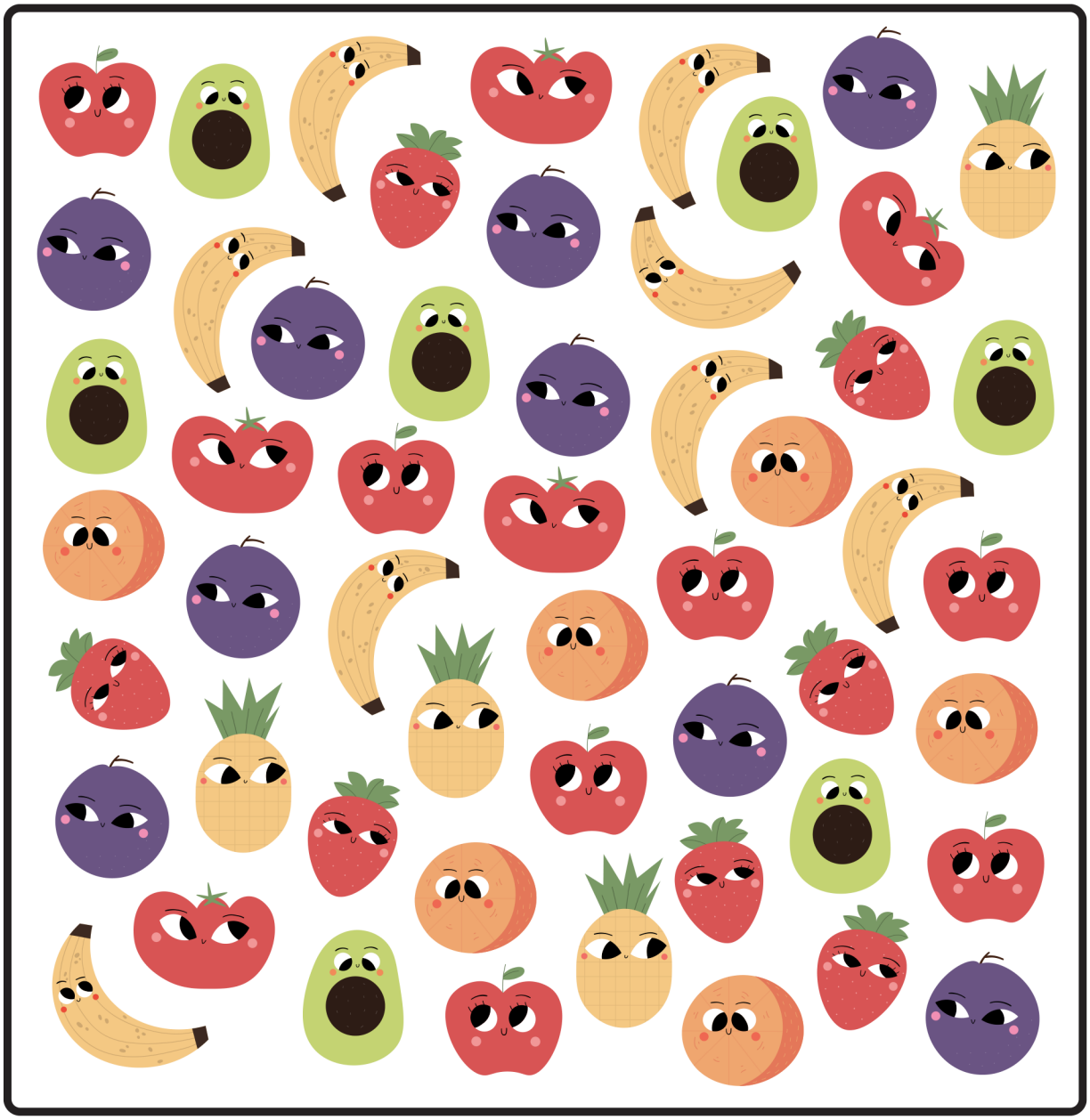

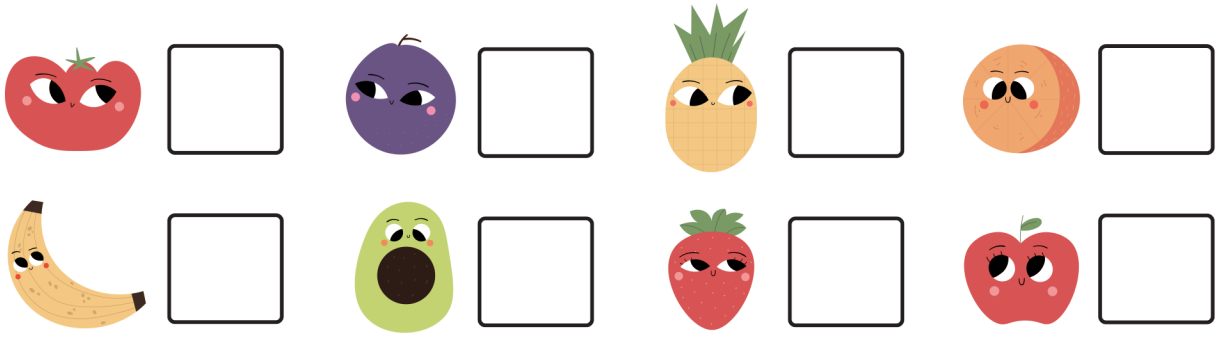

Count and write your answers in the chart below

playfulllearningpath.com

Name: _____ Date: _____

LET'S COUNT OCEAN ANIMALS

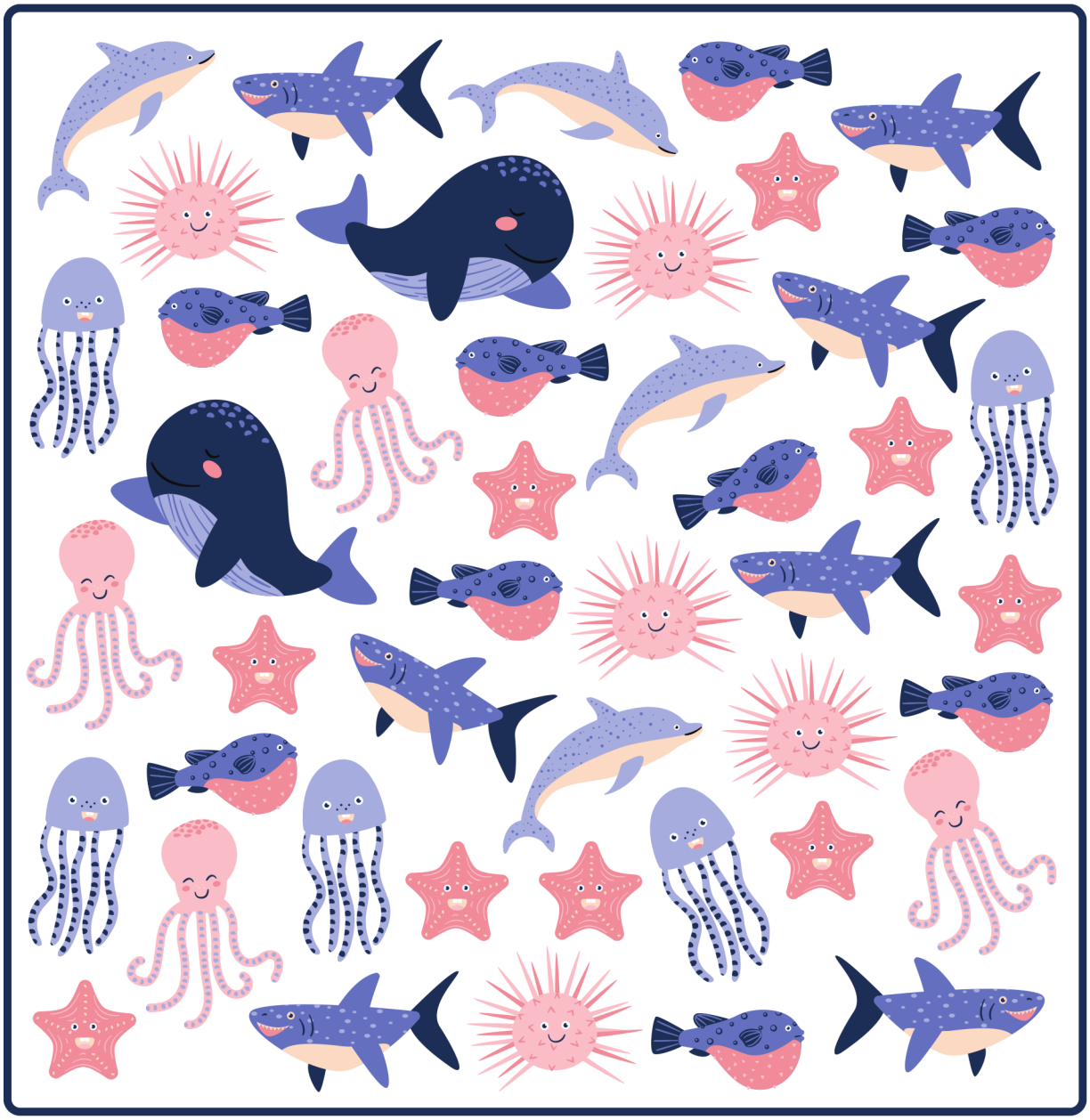

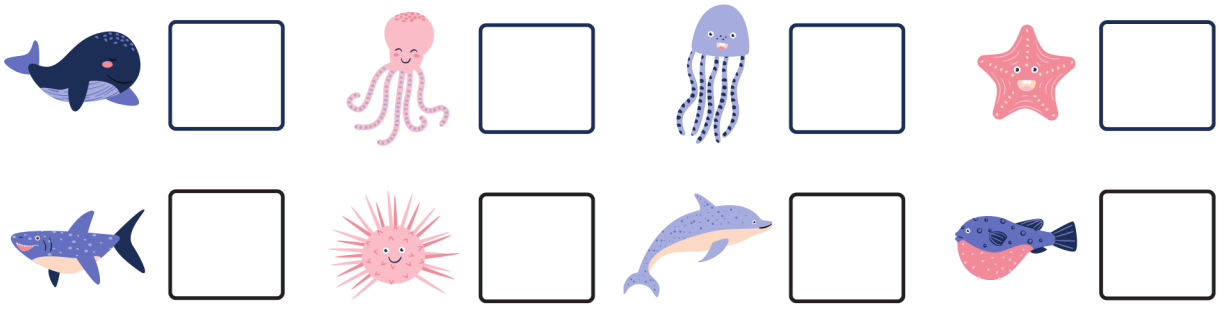

Count and write your answers in the chart below

Name :

Class :

Let's Count the Flowers

Take a look at the flower pictures below. Count and write down the number of flowers in each pot.

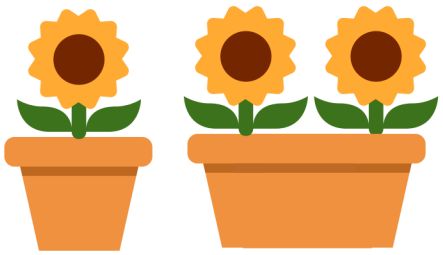

1 + 2 = ...

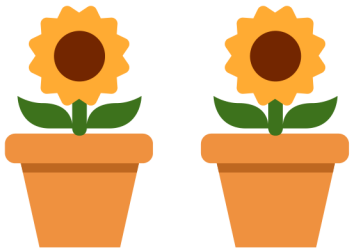

1 + 1 = ...

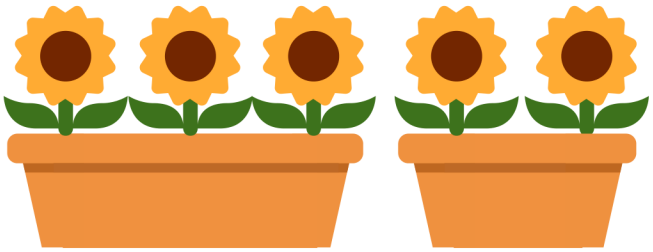

3 + 2 = ...

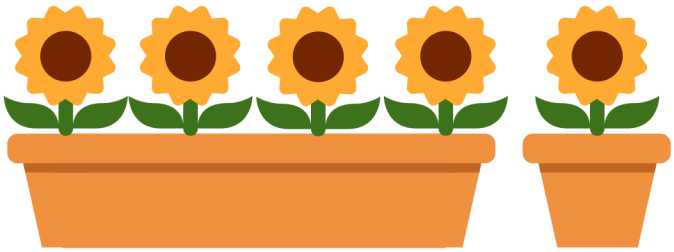

4 + 1 = ...

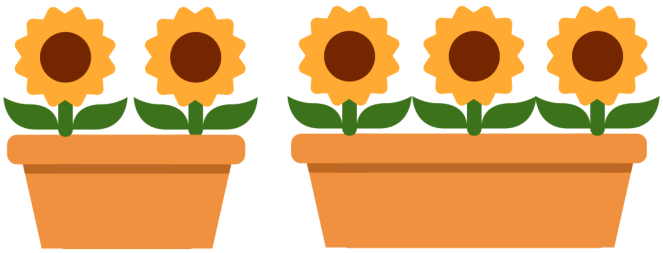

2 + 3 = ...

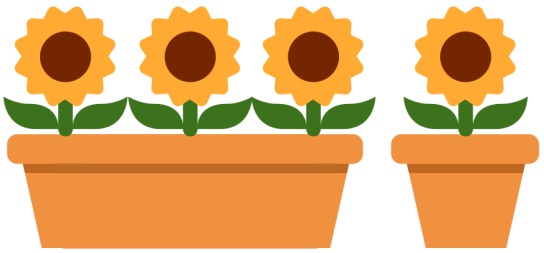

3 + 1 = ...

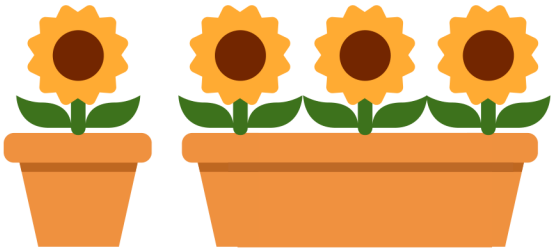

1 + 3 = ...

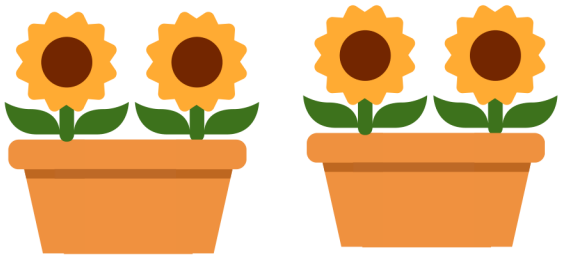

2 + 2 = ...

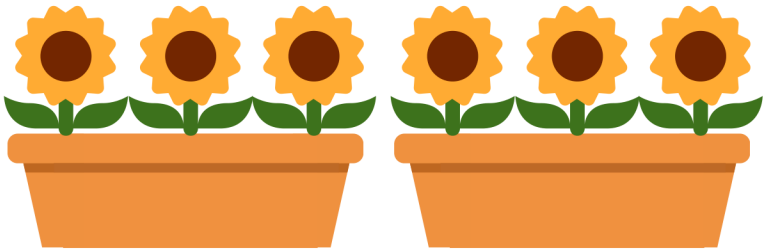

3 + 3 = ...

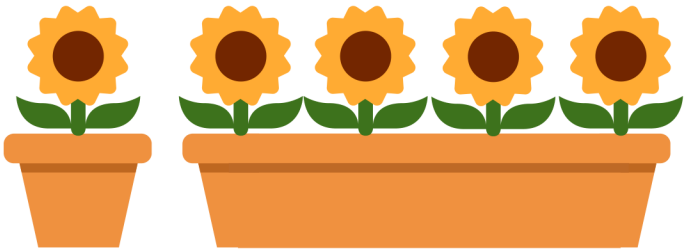

1 +4 = ...

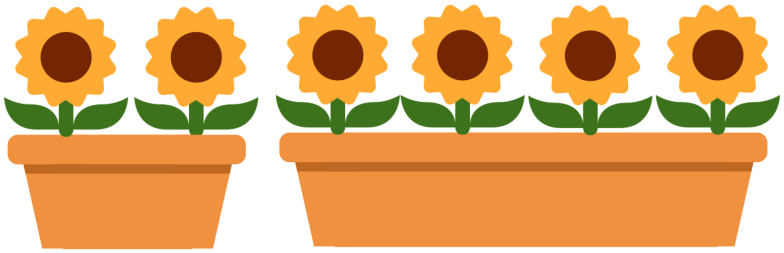

2 + 4 = ...

Name _____ Date _____

ADDITION TO 5

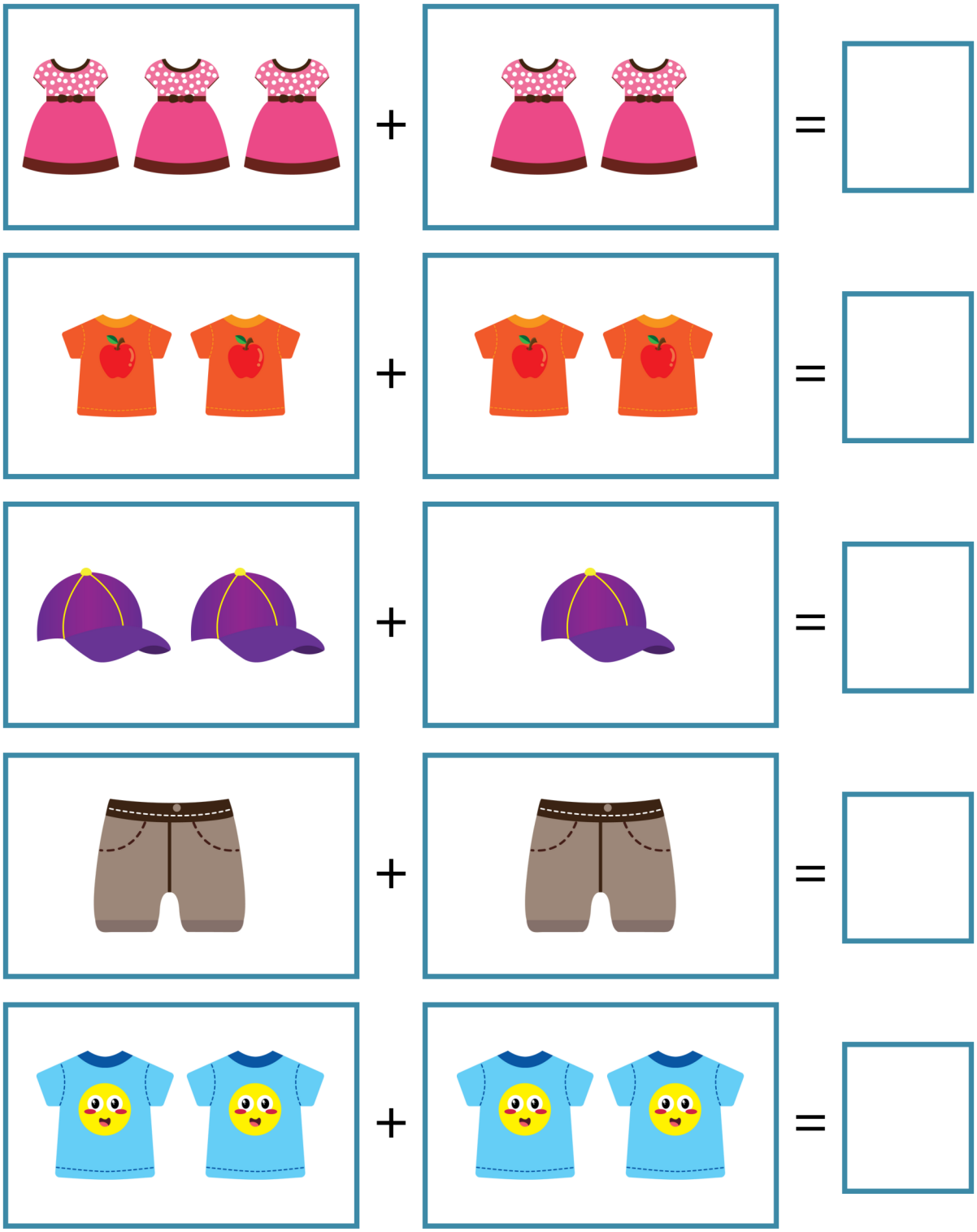

Count the pictures. Add and write the correct sum in the box.

Name _____ Date _____

ADDITION TO 5

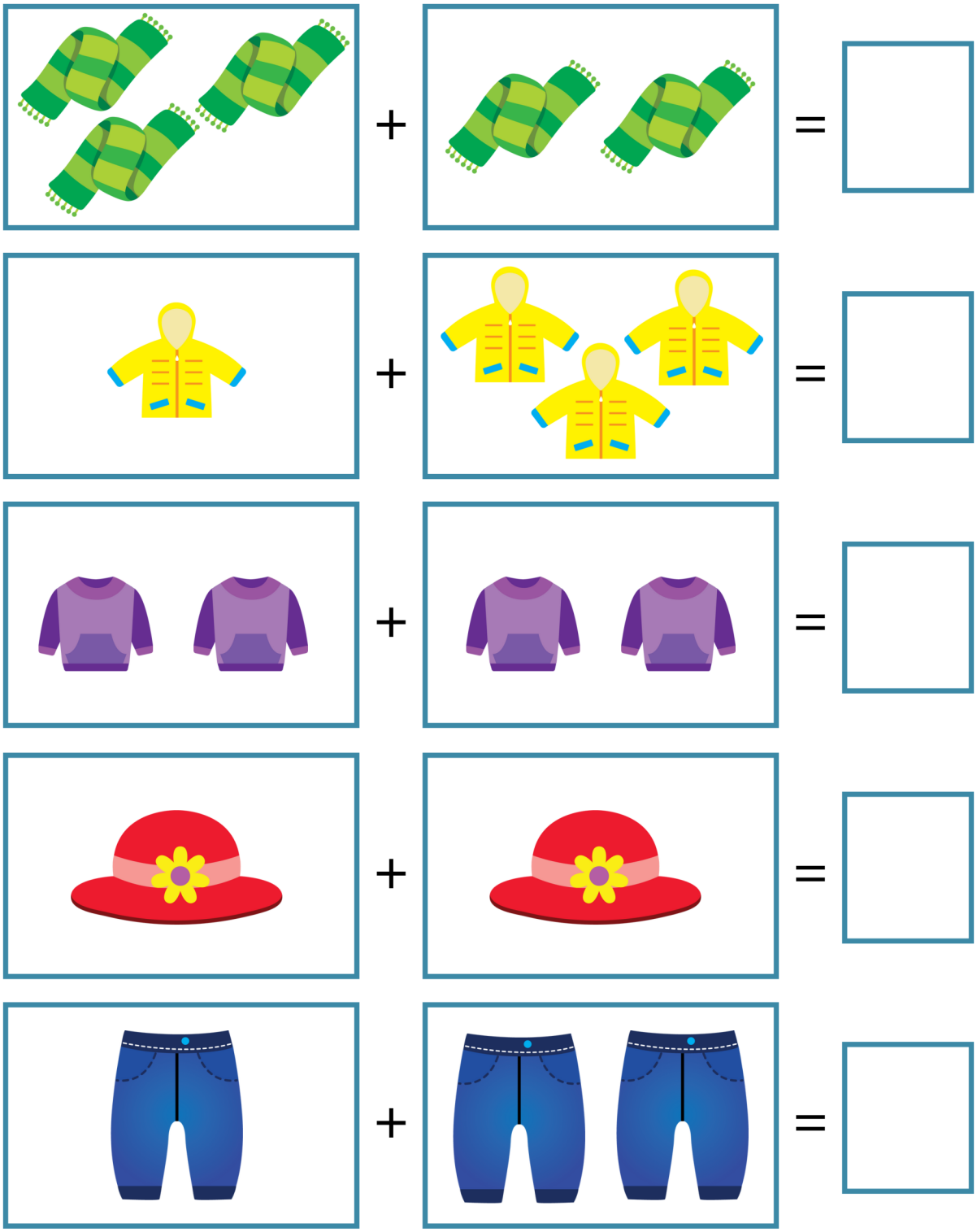

Count the pictures. Add and write the correct sum in the box.

Name _____ Date _____

ADDITION TO 5

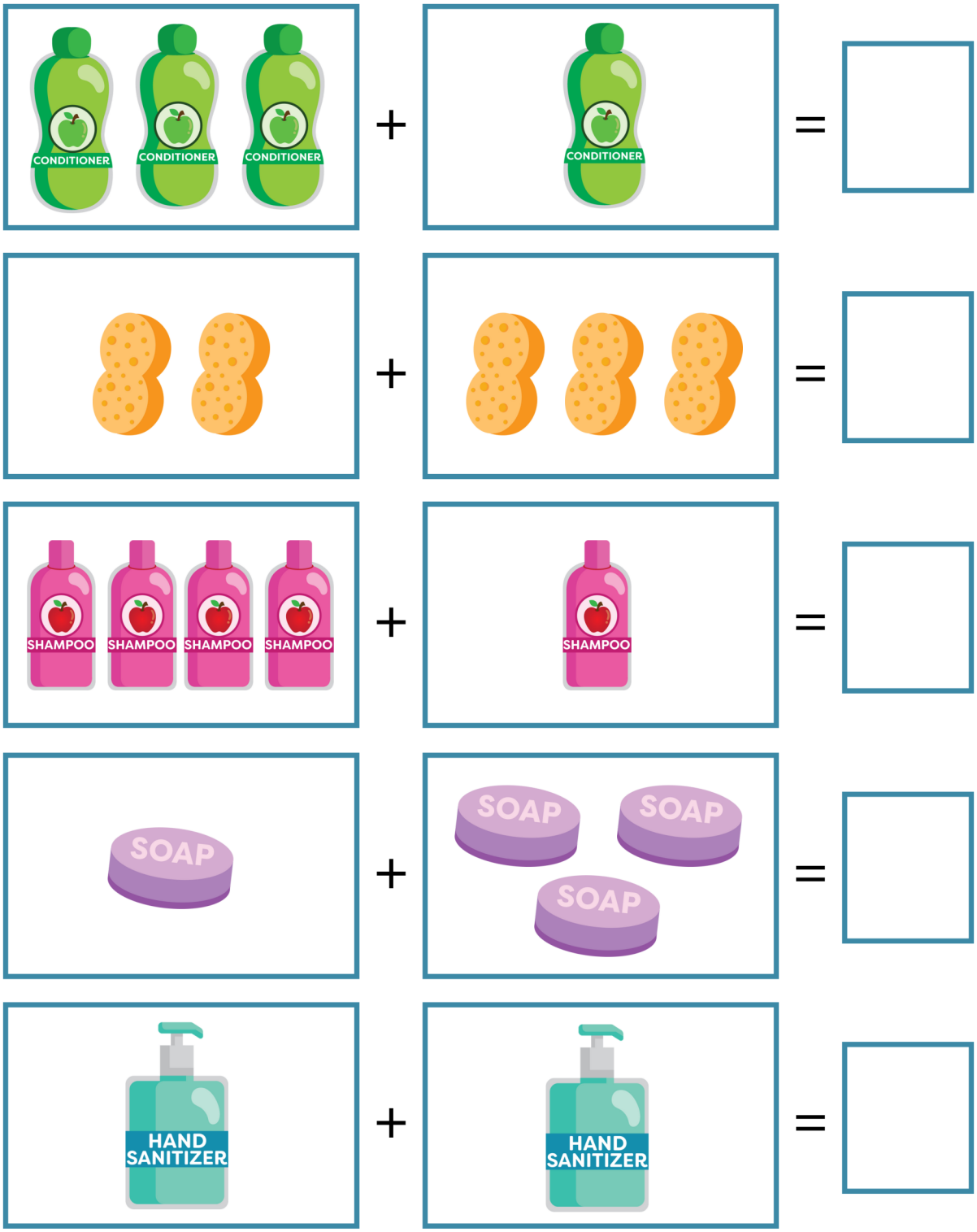

Count the pictures. Add and write the correct sum in the box.

Name _____ Date _____

ADDITION TO 5

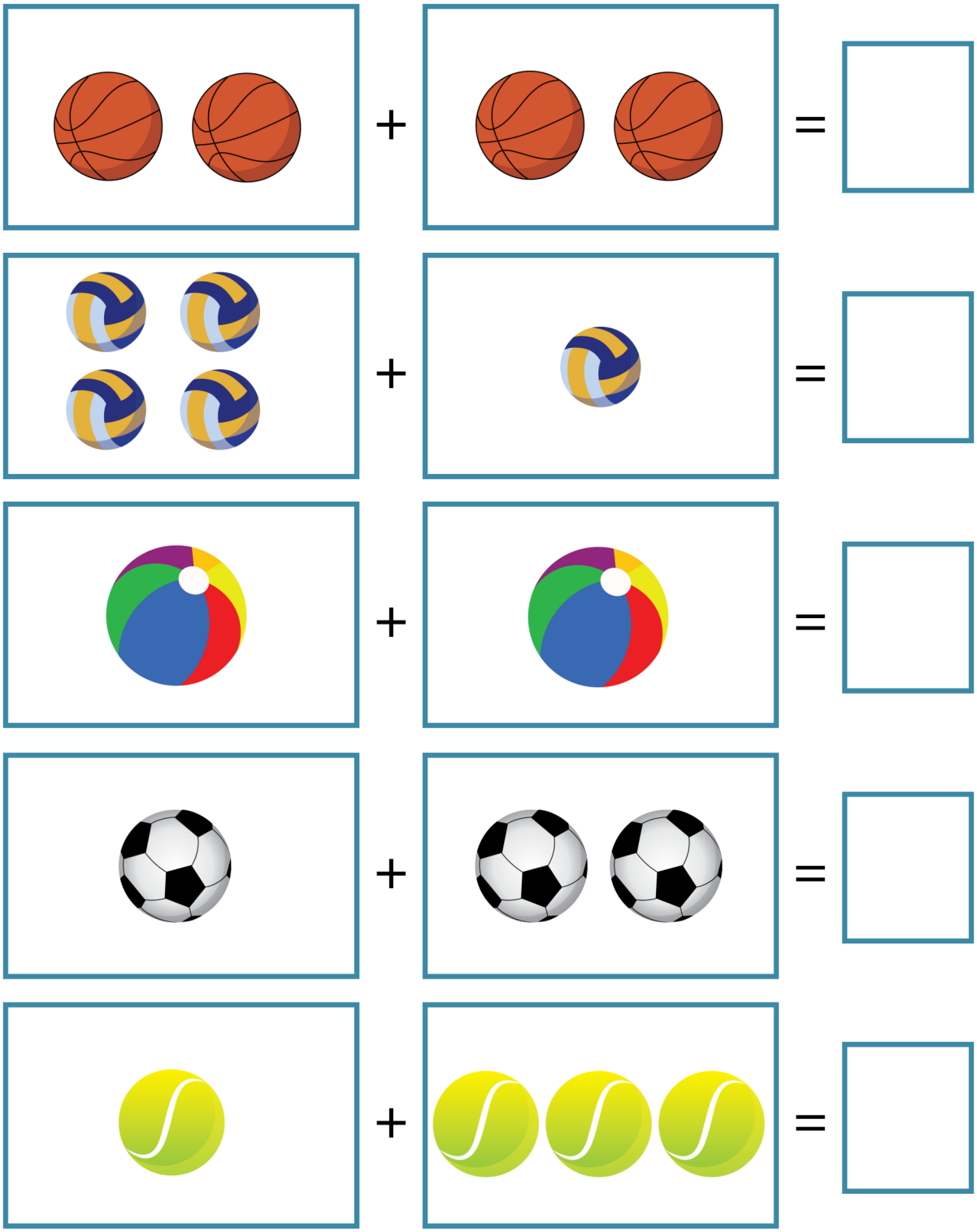

Count the pictures. Add and write the correct sum in the box.

Name _____ Date _____

ADDITION TO 5

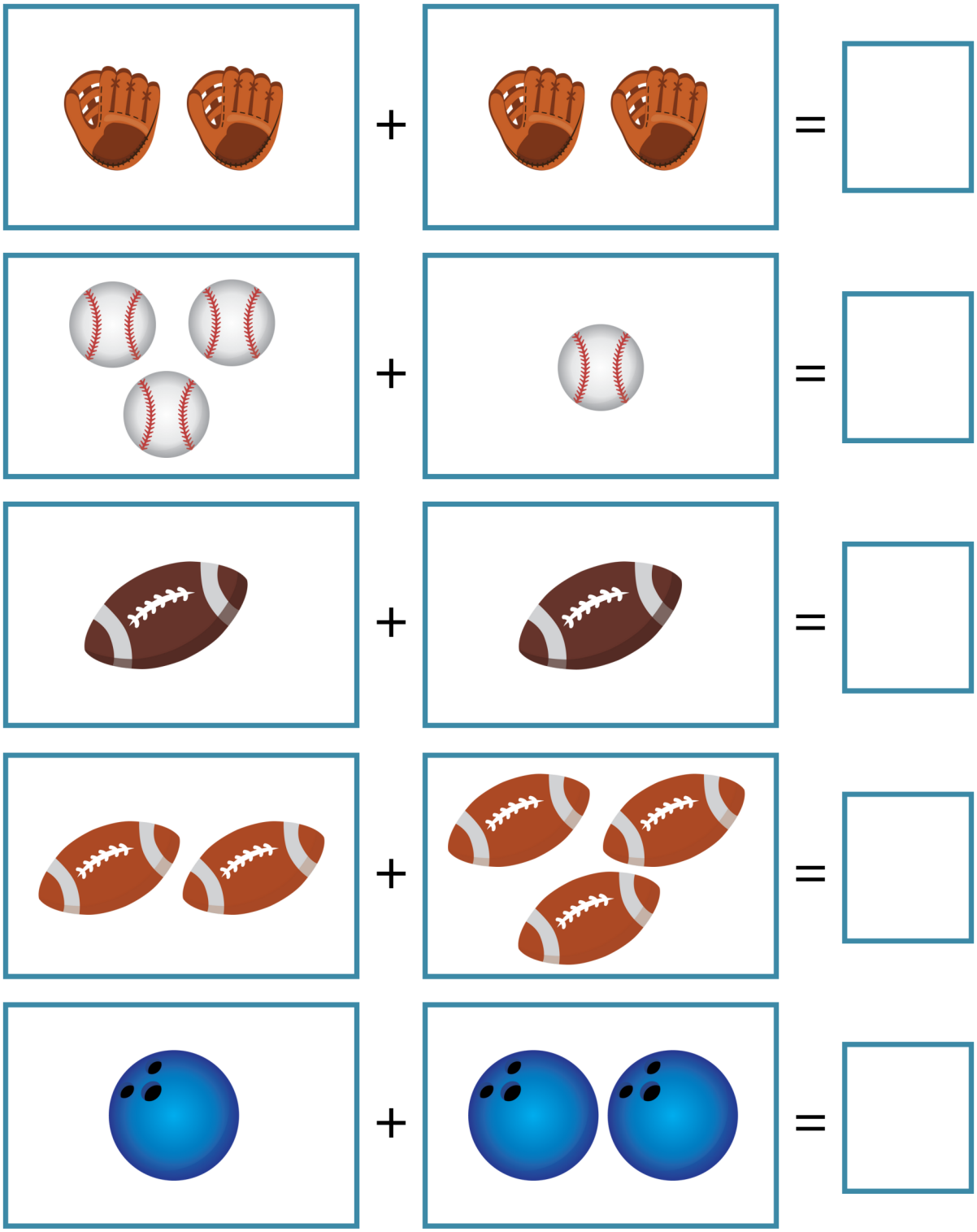

Count the pictures. Add and write the correct sum in the box.

Name _____ Date _____

ADDITION TO 10

Count the pictures. Add and write the correct sum in the box.

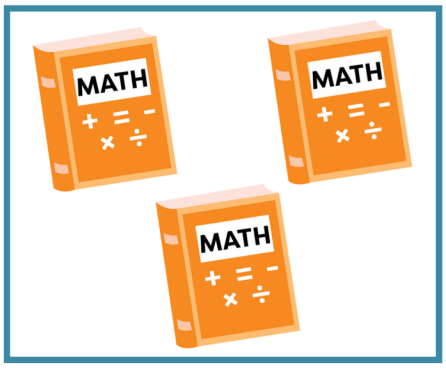

+

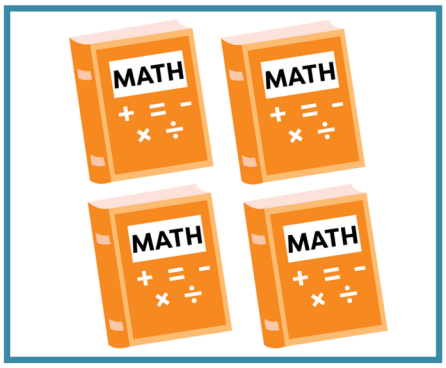

= ☐

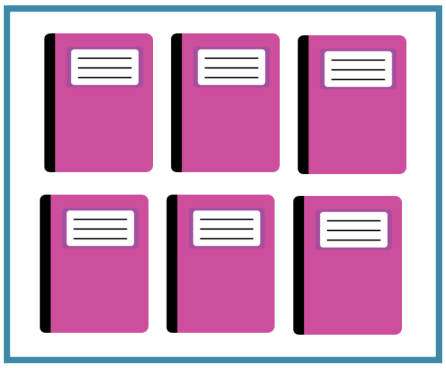

+

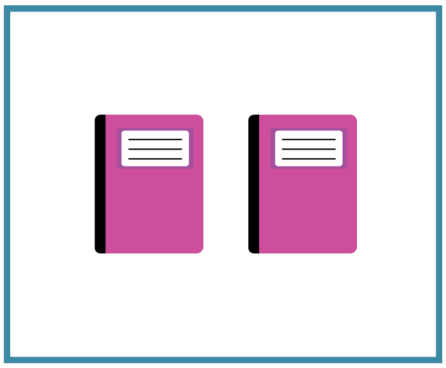

= ☐

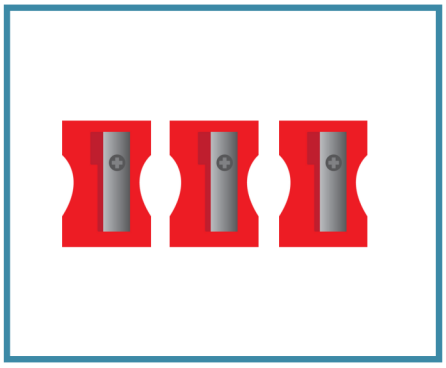

+

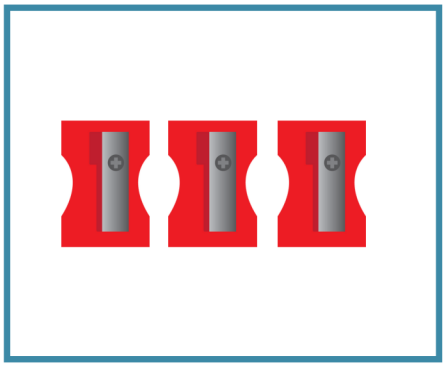

= ☐

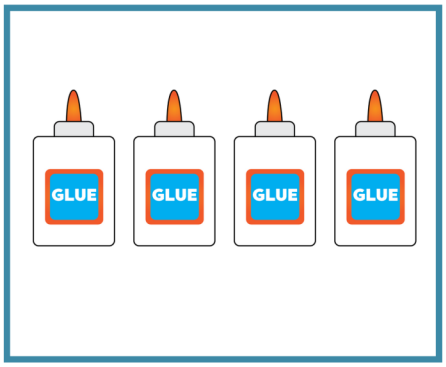

+

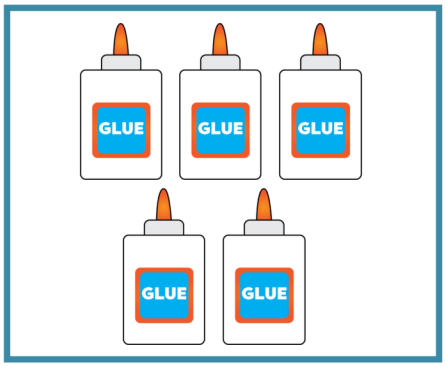

= ☐

Name _____ Date _____

ADDITION TO 10

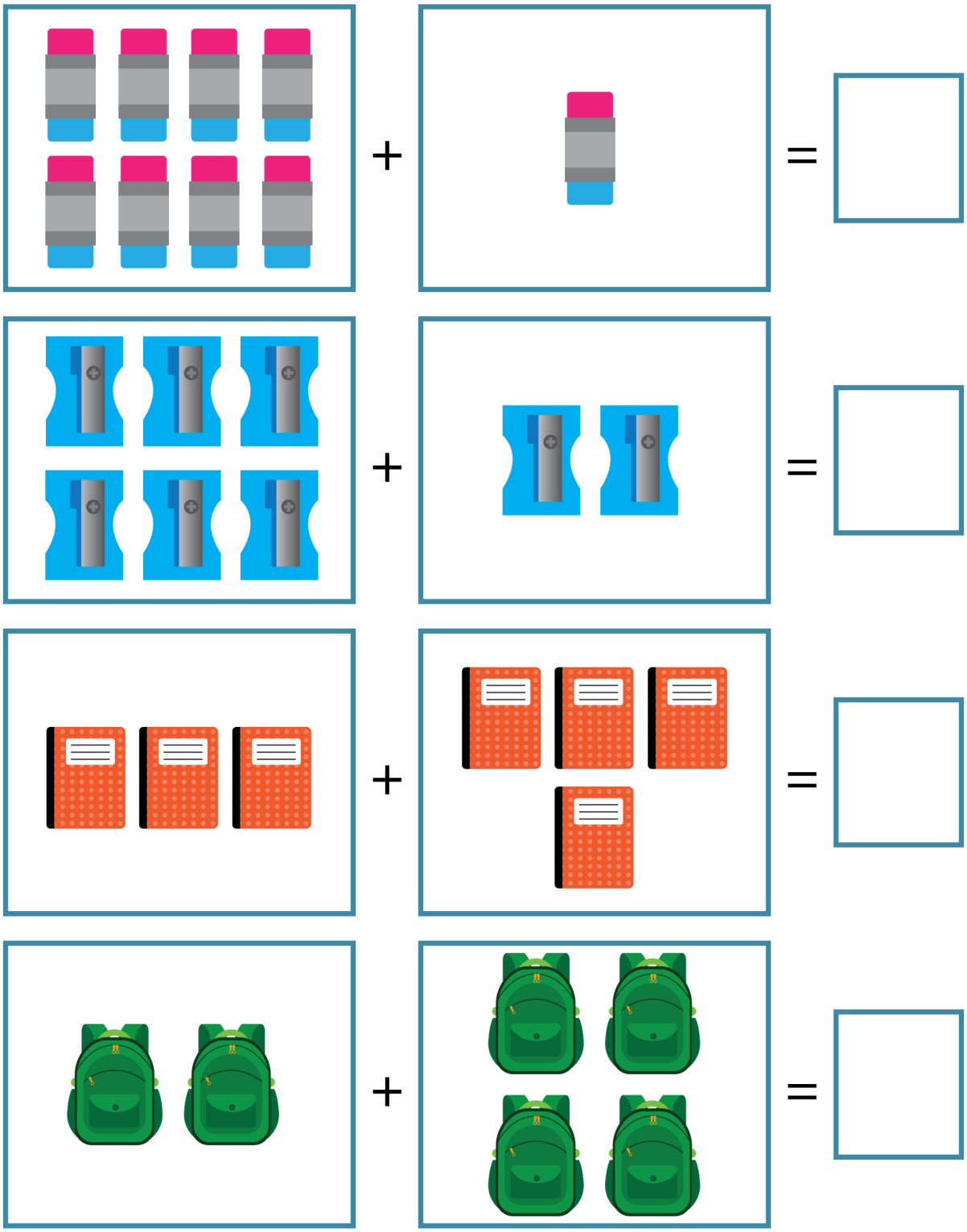

Count the pictures. Add and write the correct sum in the box.

playfulllearningpath.com

Name _____ Date _____

ADDITION TO 10

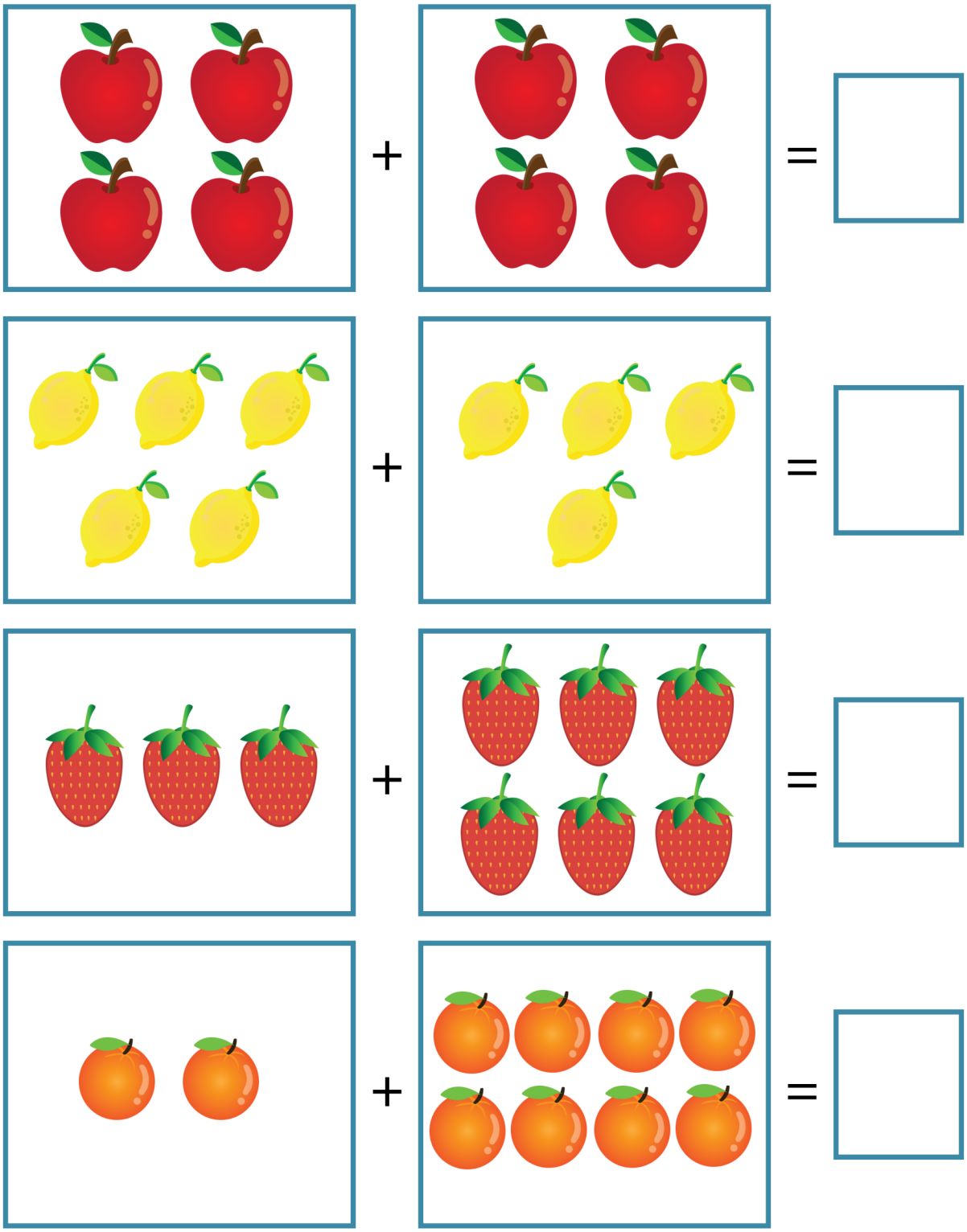

Count the pictures. Add and write the correct sum in the box.

Name _____ Date _____

ADDITION TO 10

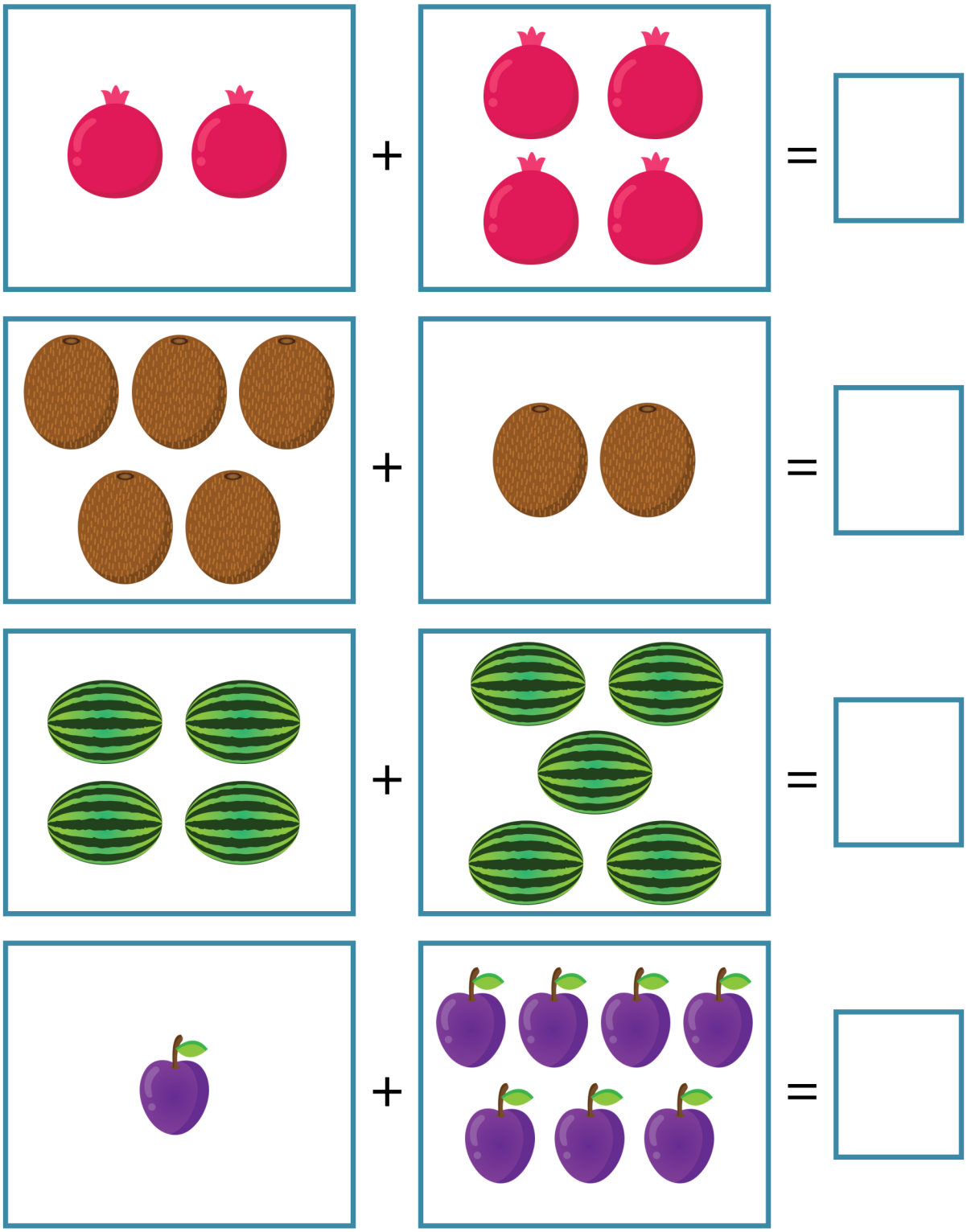

Count the pictures. Add and write the correct sum in the box.

Name _____ Date _____

ADDITION TO 10

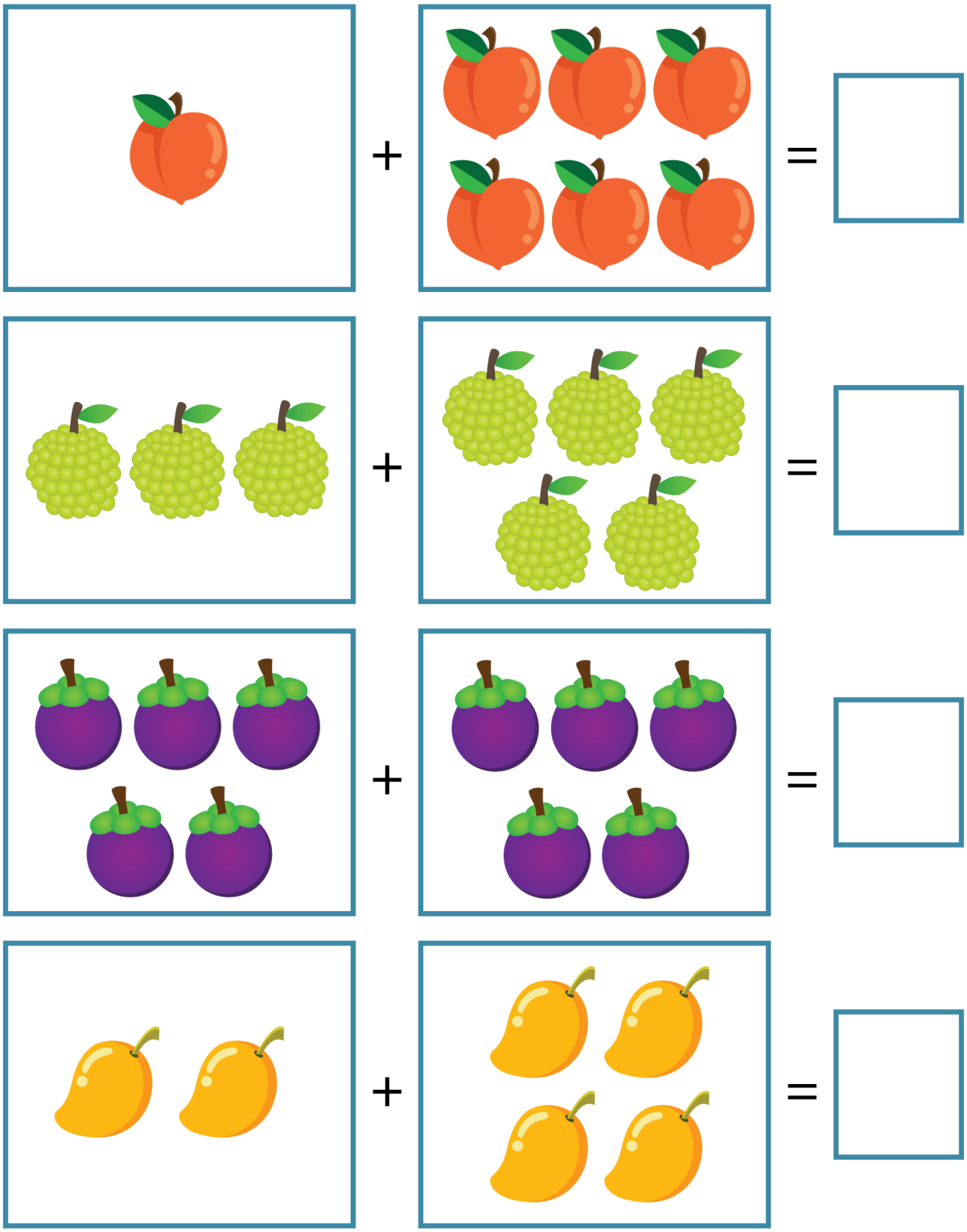

Count the pictures. Add and write the correct sum in the box.

Name _____ Date _____

ADDITION TO 15

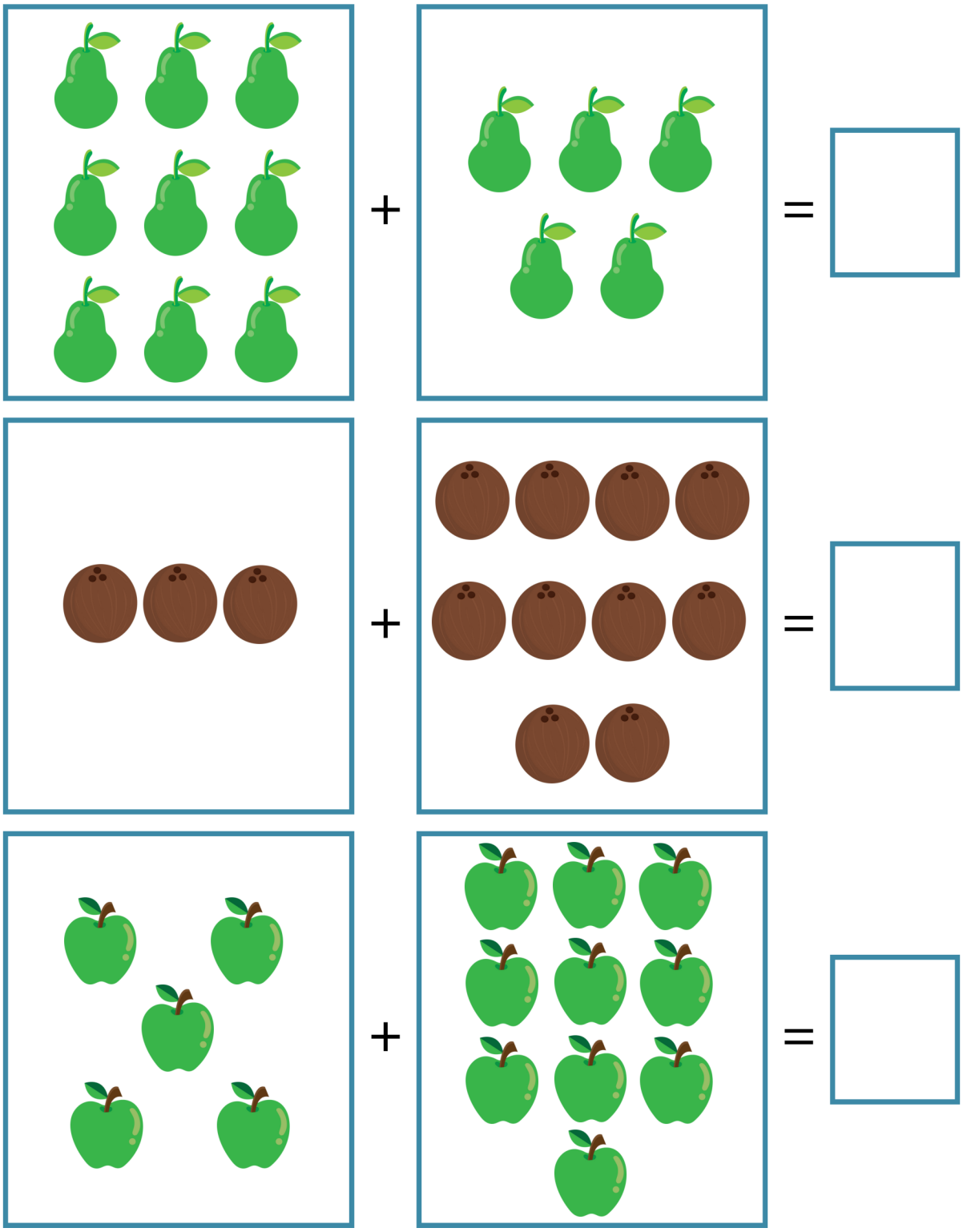

Count the pictures. Add and write the correct sum in the box.

Name _____ Date _____

ADDITION TO 15

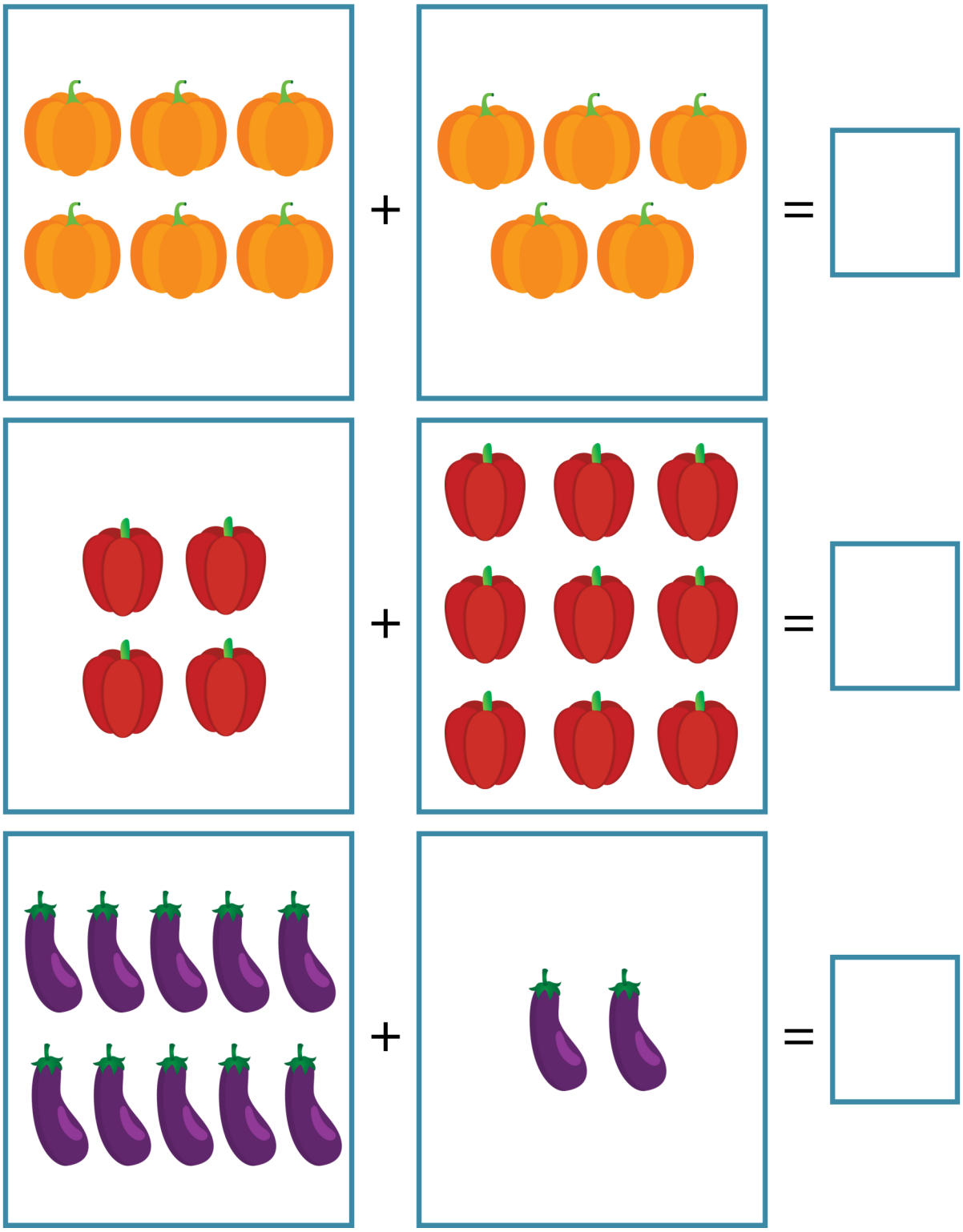

Count the pictures. Add and write the correct sum in the box.

Name _____ Date _____

ADDITION TO 15

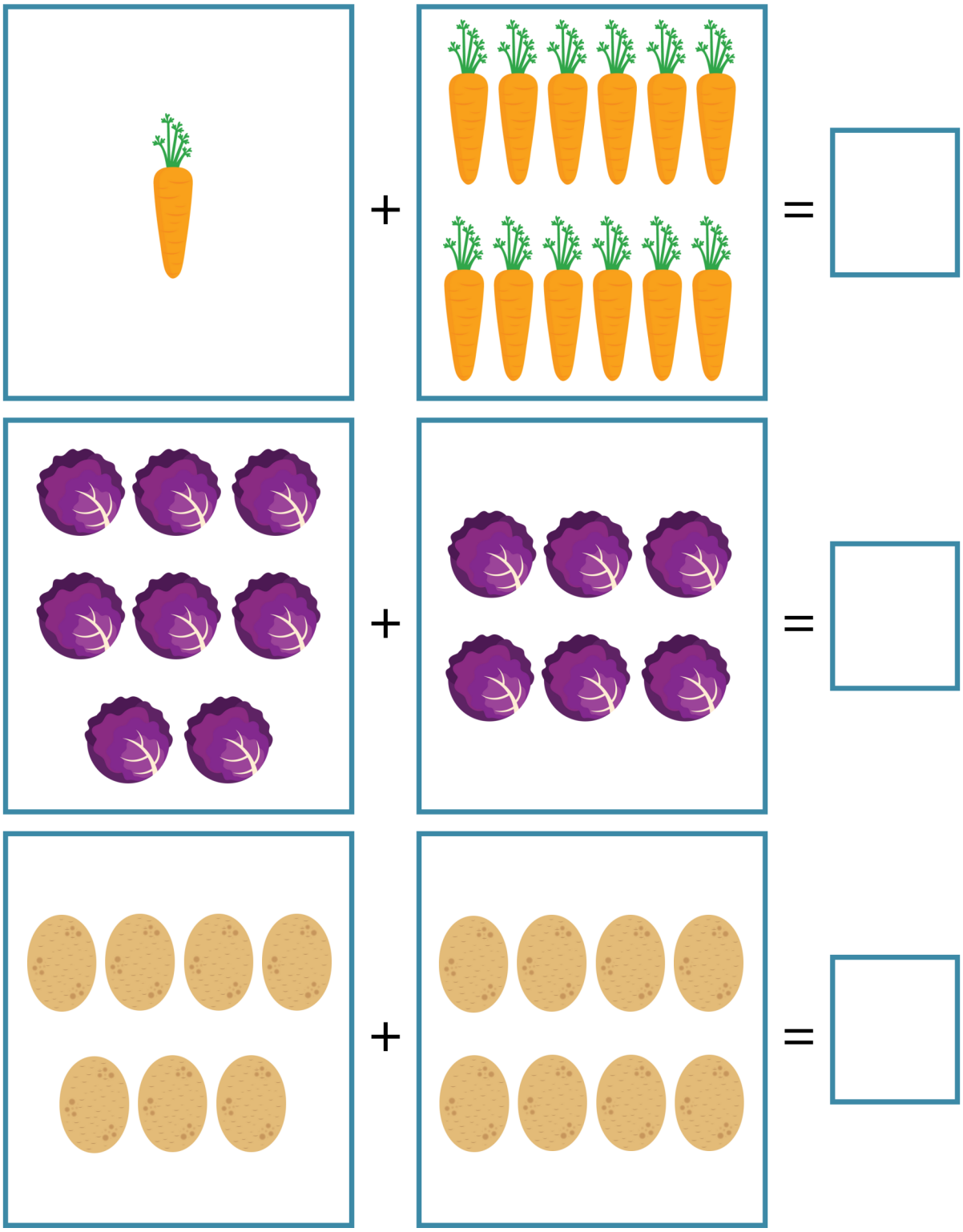

Count the pictures. Add and write the correct sum in the box.

Name _____ Date _____

ADDITION TO 15

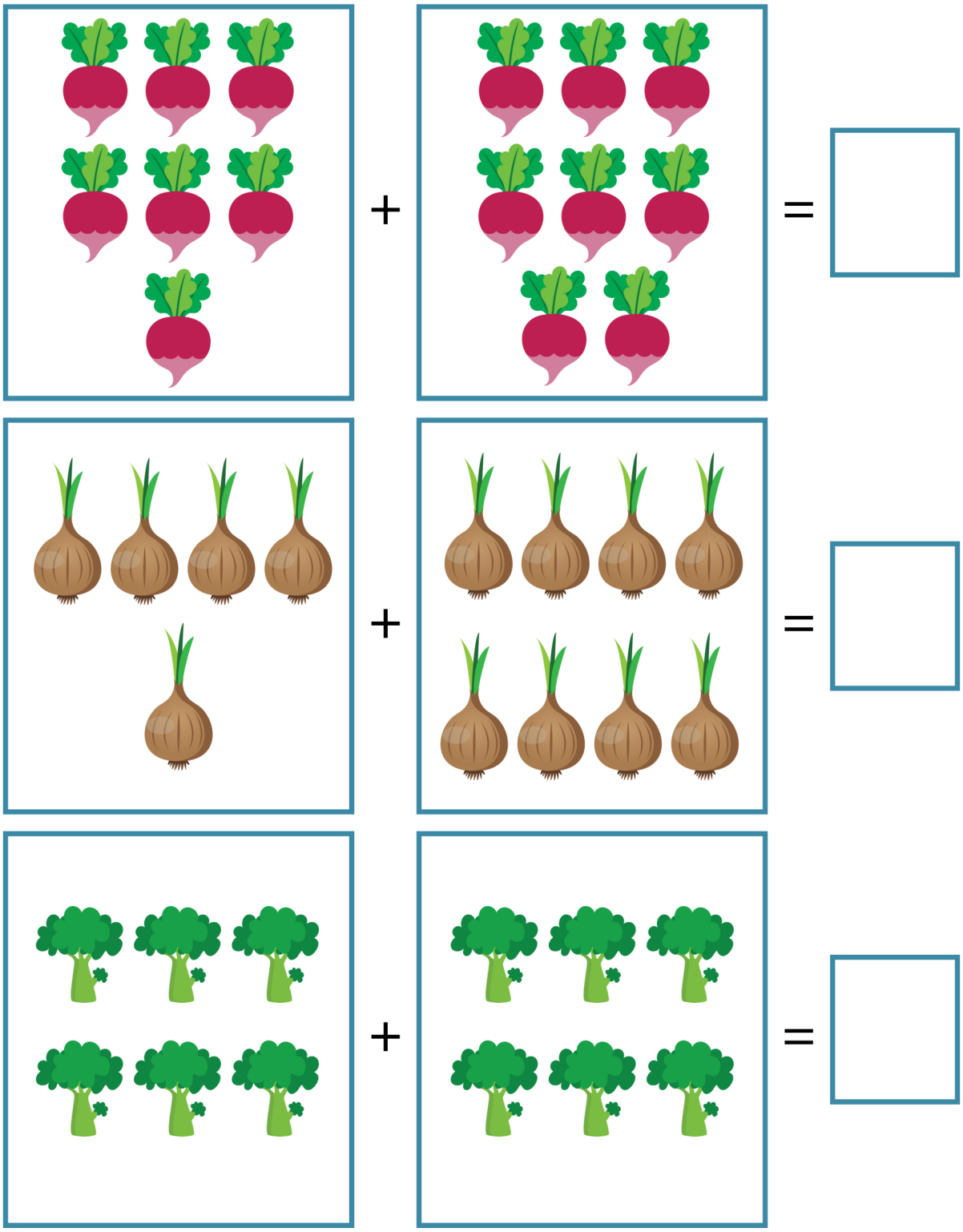

Count the pictures. Add and write the correct sum in the box.

Name _____ Date _____

ADDITION TO 15

Count the pictures. Add and write the correct sum in the box.

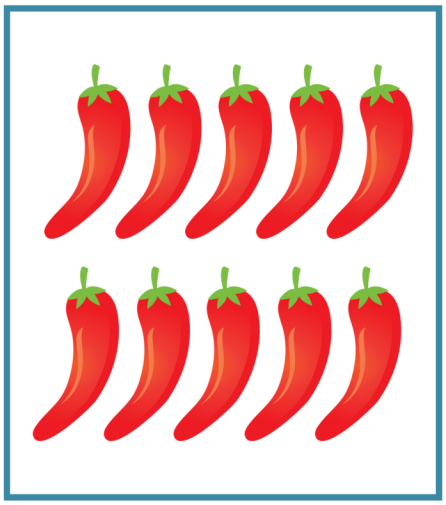

+

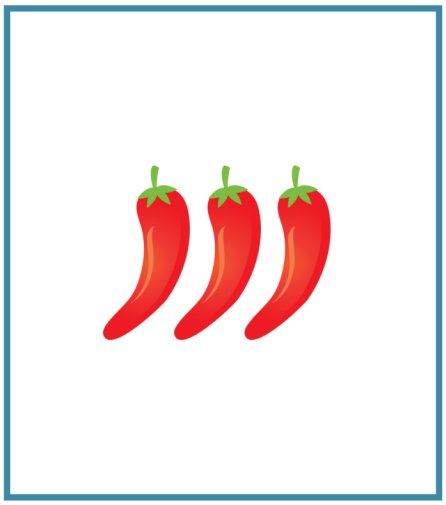

= ☐

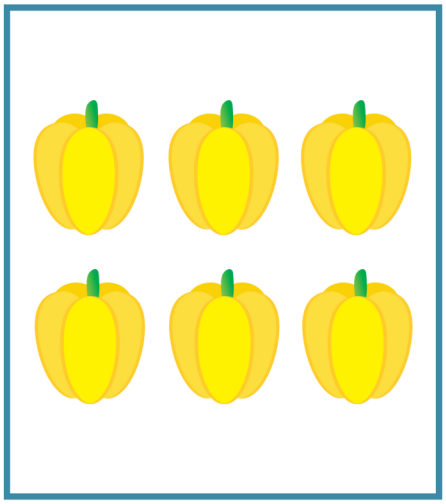

+

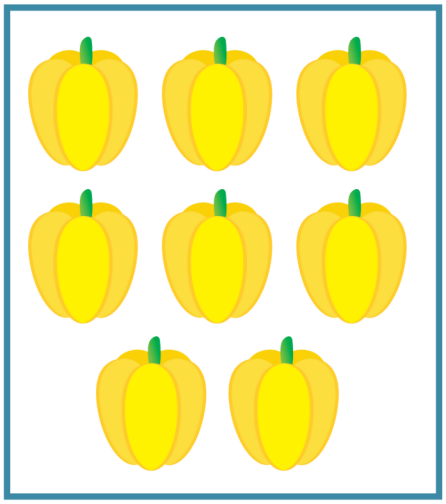

= ☐

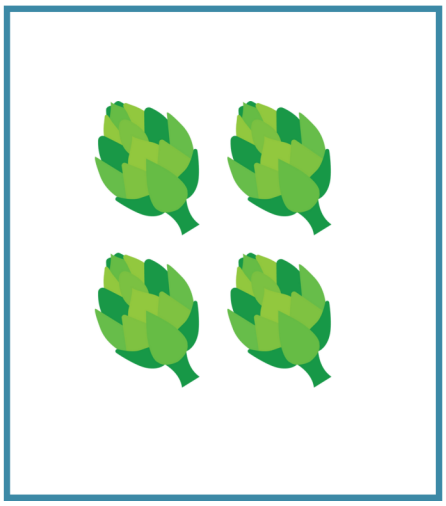

+

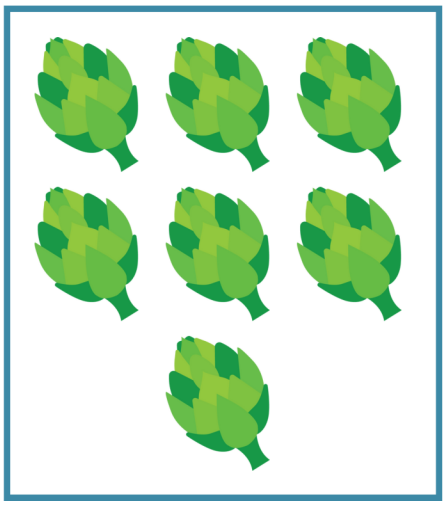

= ☐

Name _____ Date _____

ADDITION TO 20

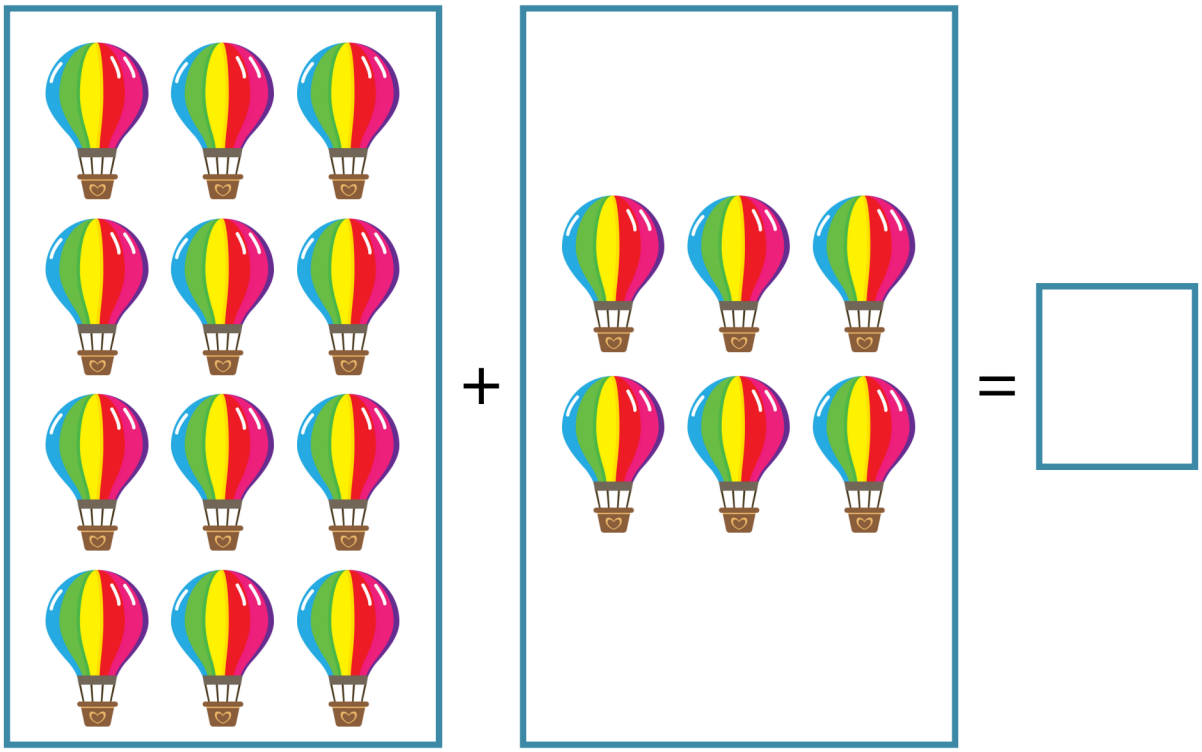

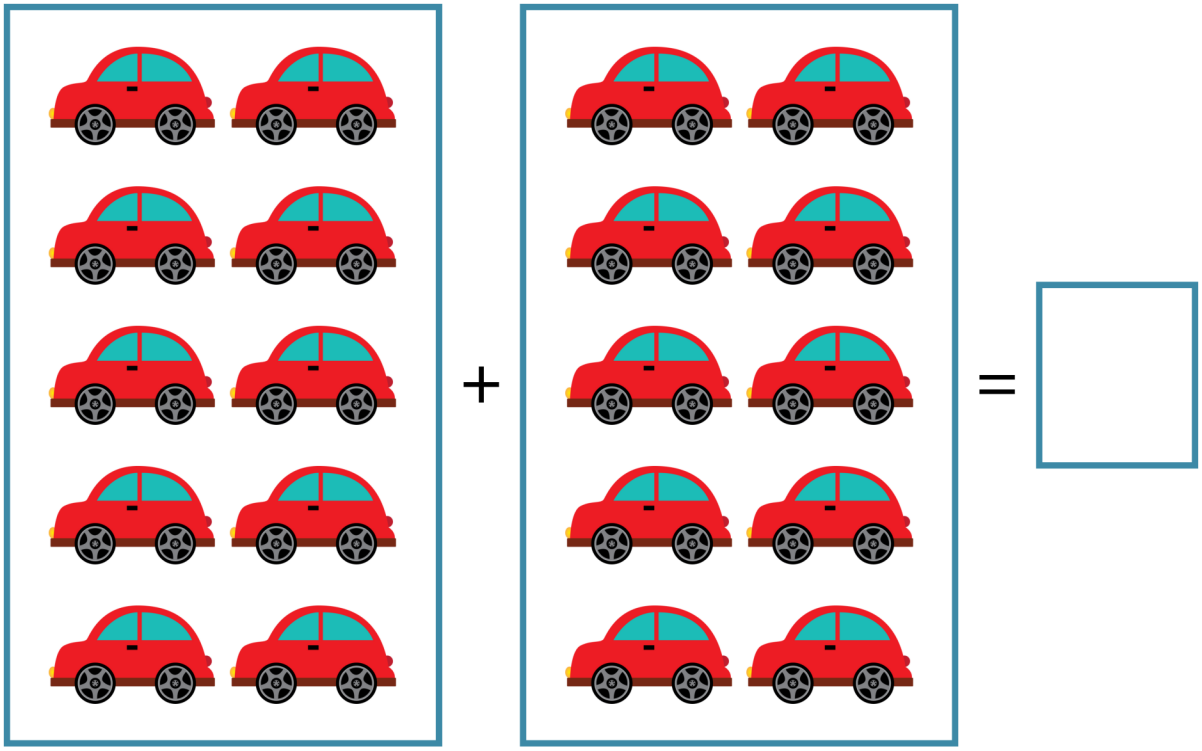

Count the pictures. Add and write the correct sum in the box.

Name _____ Date _____

ADDITION TO 20

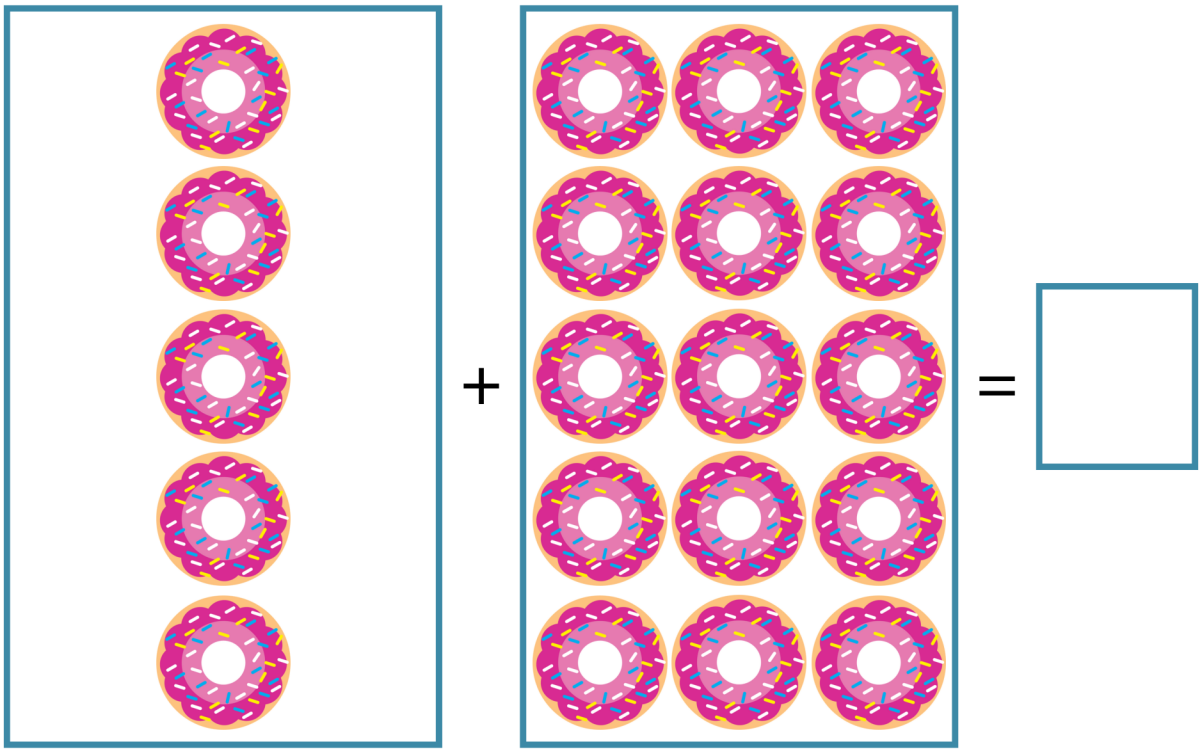

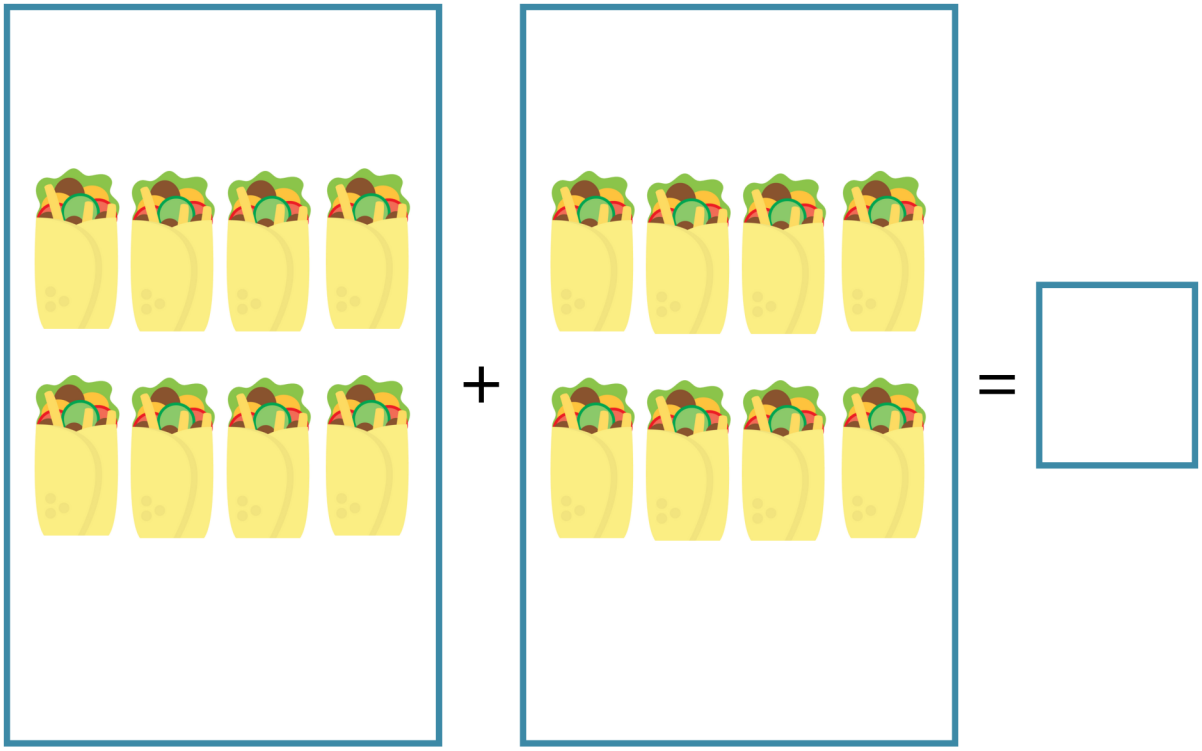

Count the pictures. Add and write the correct sum in the box.

Name _____ Date _____

ADDITION TO 20

Count the pictures. Add and write the correct sum in the box.

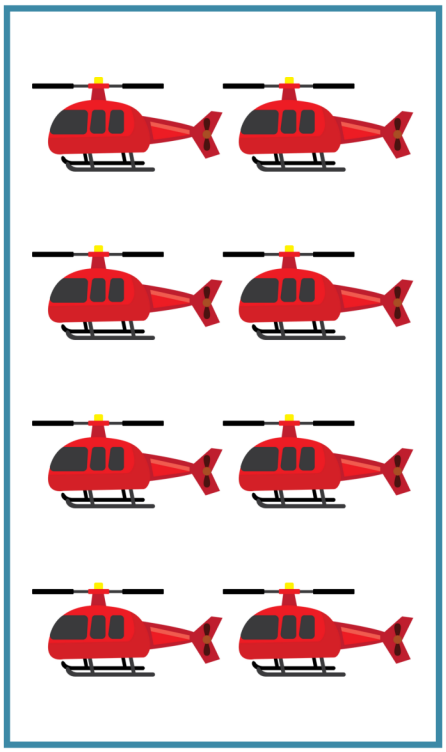

+

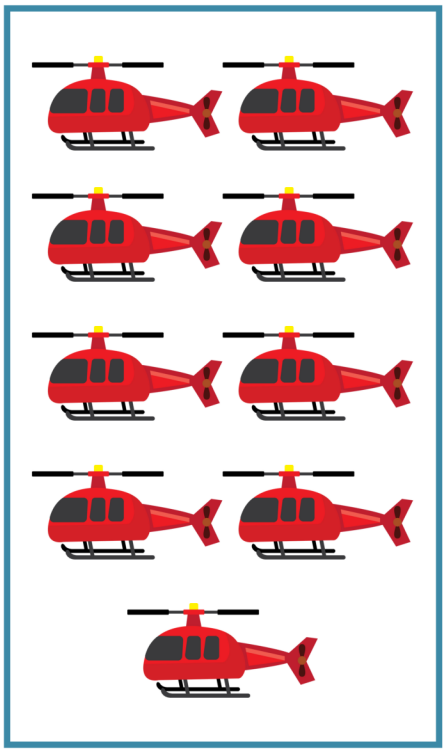

= ☐

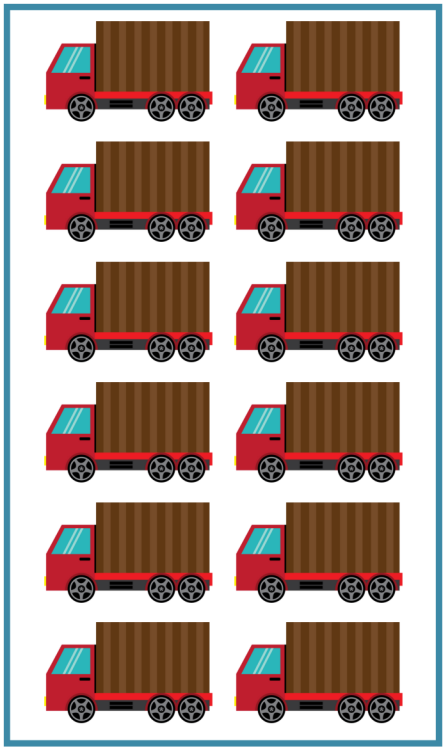

+

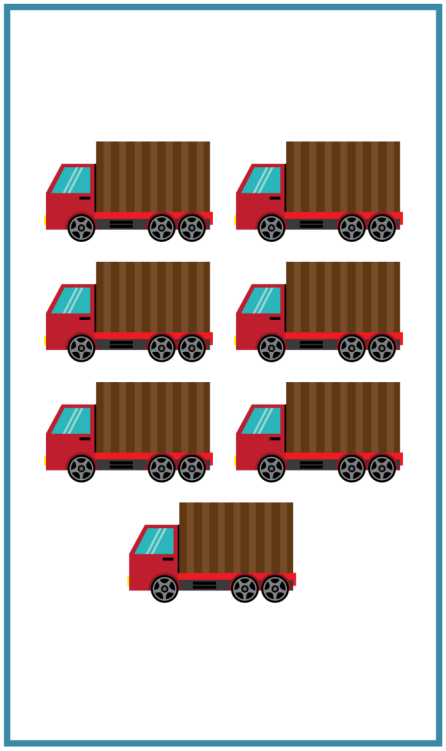

= ☐

Name _____ Date _____

ADDITION TO 20

Count the pictures. Add and write the correct sum in the box.

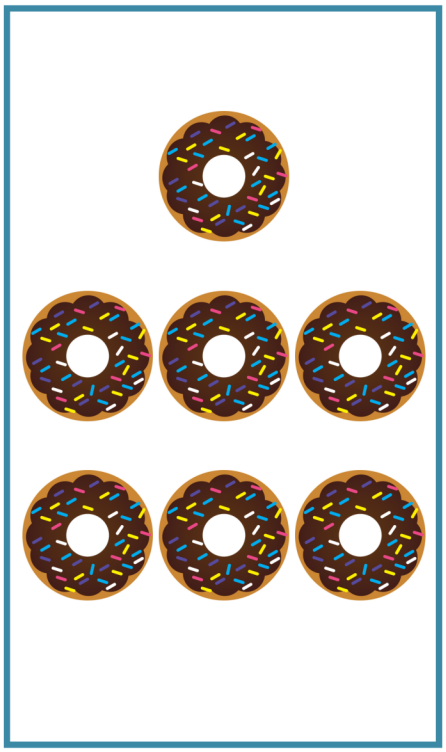

+

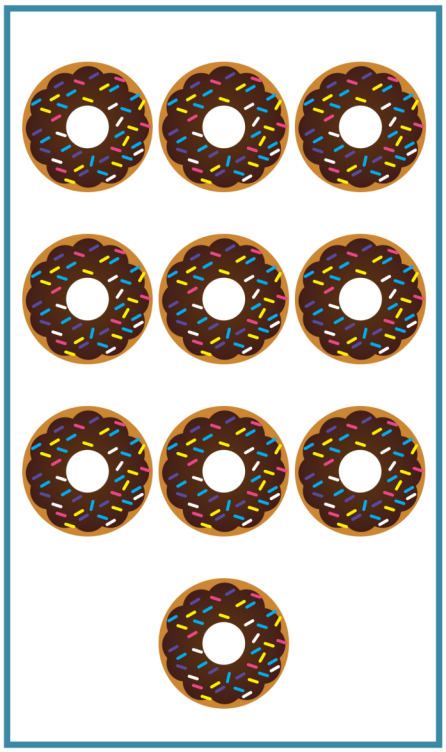

= ☐

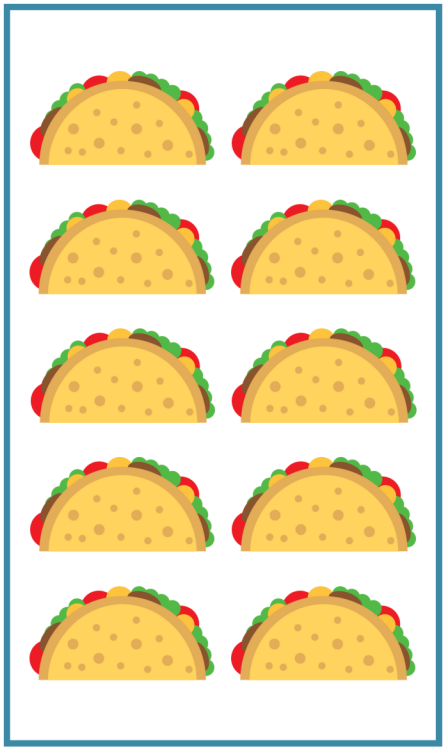

+

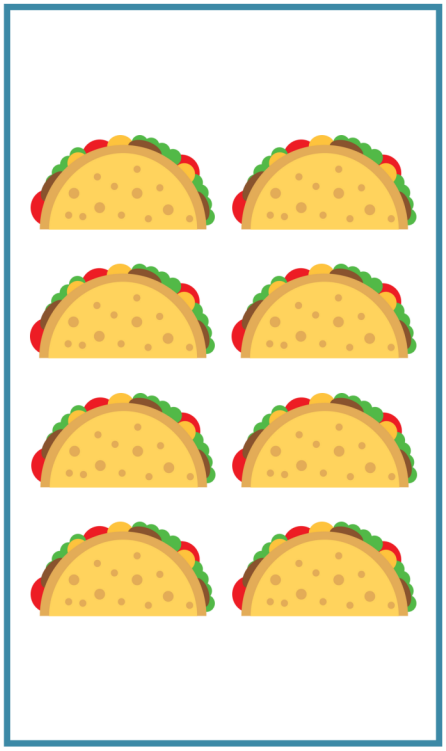

= ☐

Name _____ Date _____

ADDITION TO 20

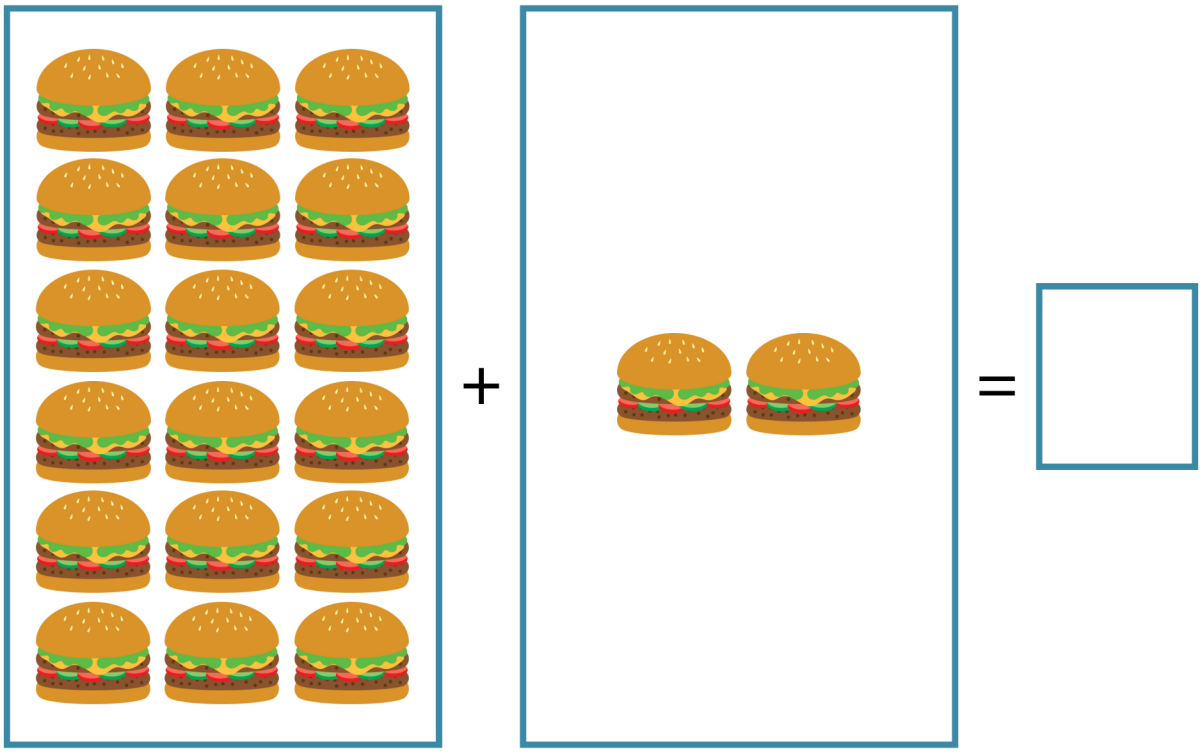

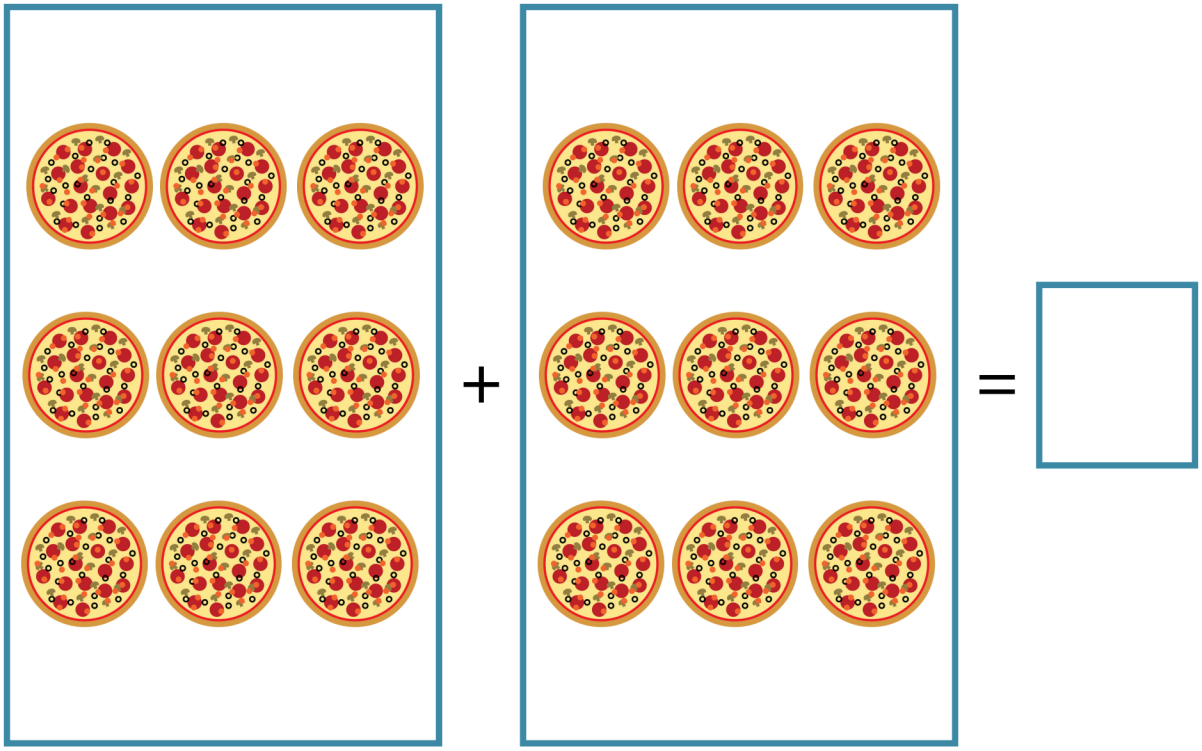

Count the pictures. Add and write the correct sum in the box.

Under the Sea Addition

Name: _____ Date: _____

Add the objects in each box and write your answer after the equal sign.

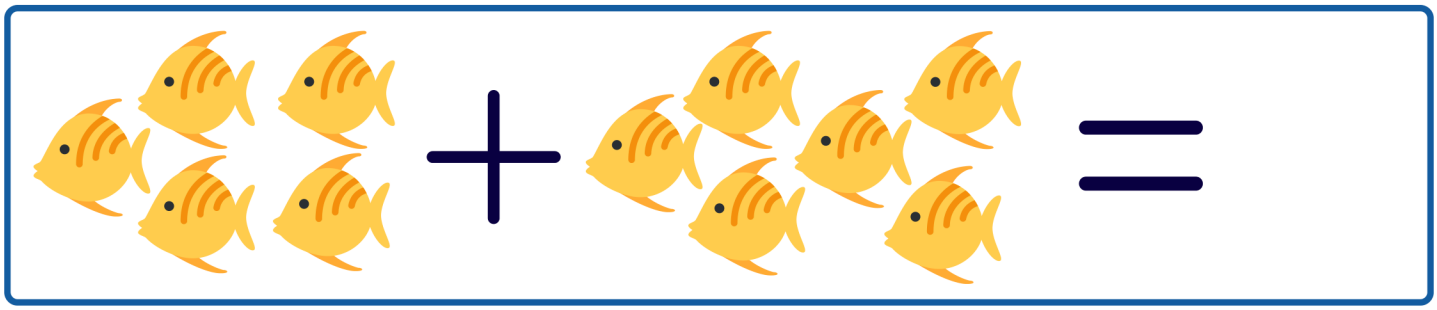

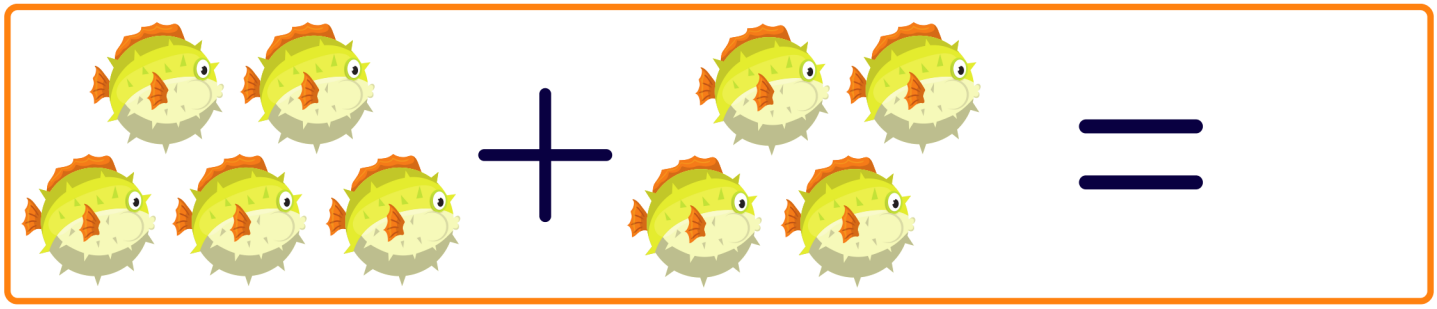

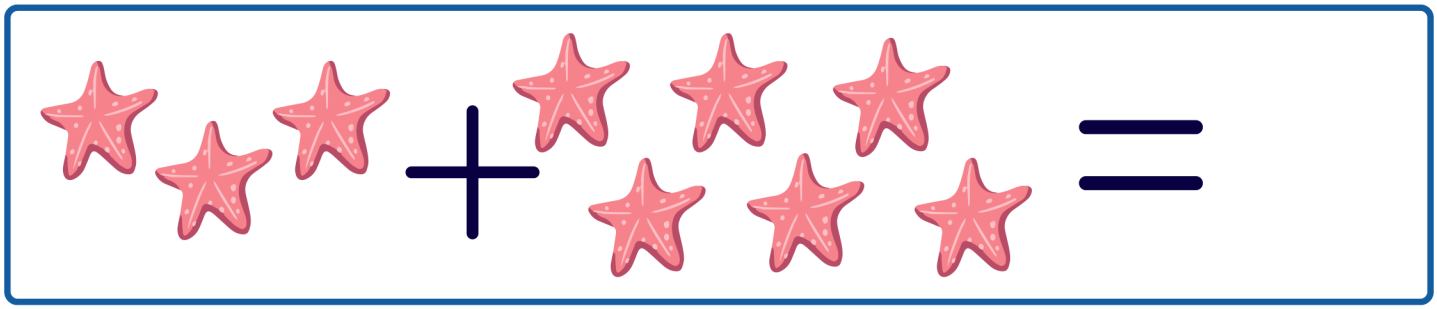

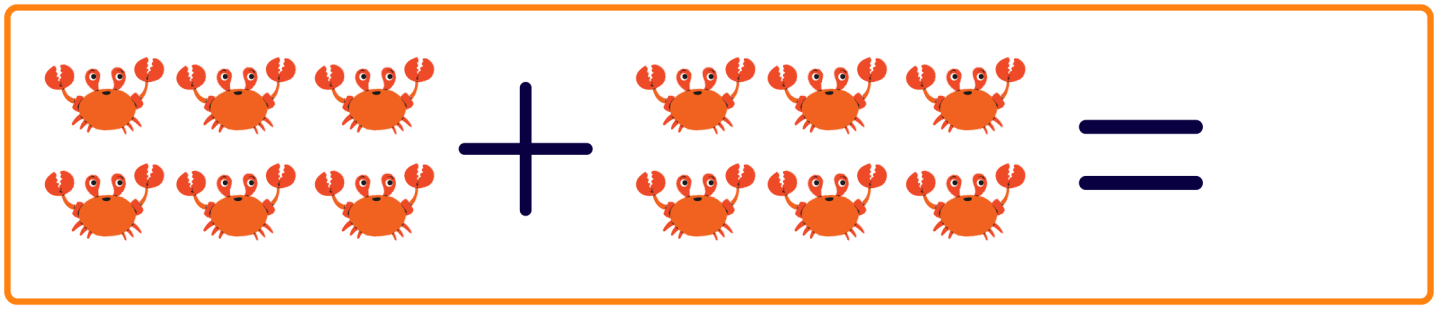

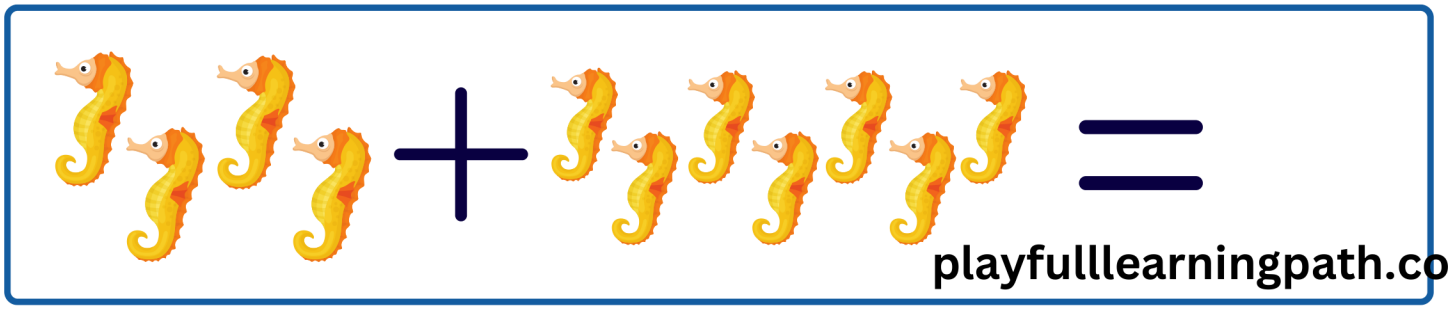

playfulllearningpath.com

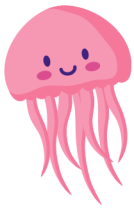

Under the Sea Addition

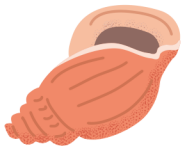

Name: _____ Date: _____

Add the objects in each box and write your answer after the equal sign.

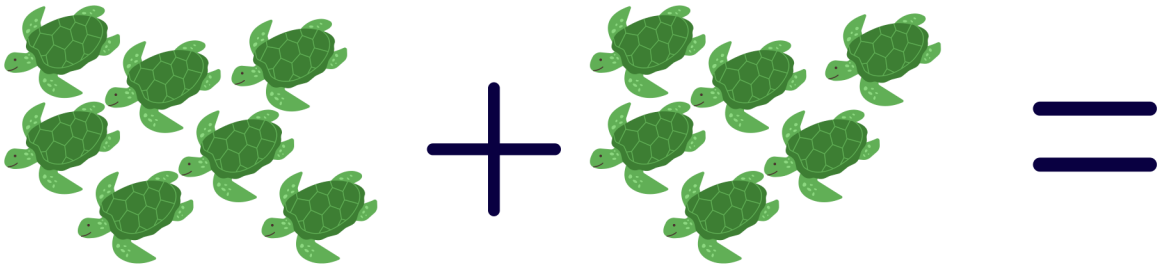

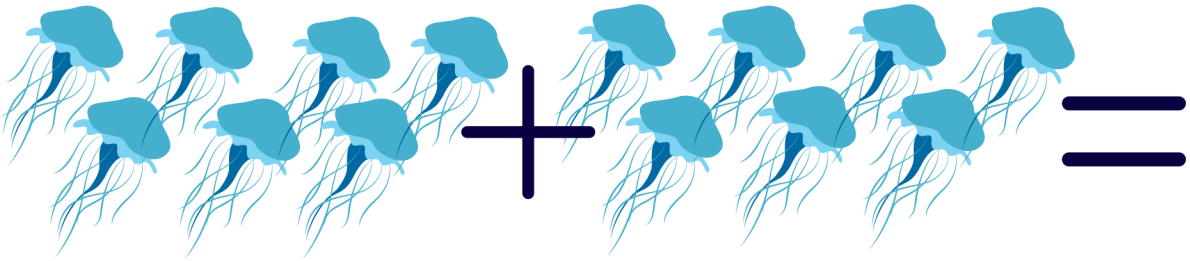

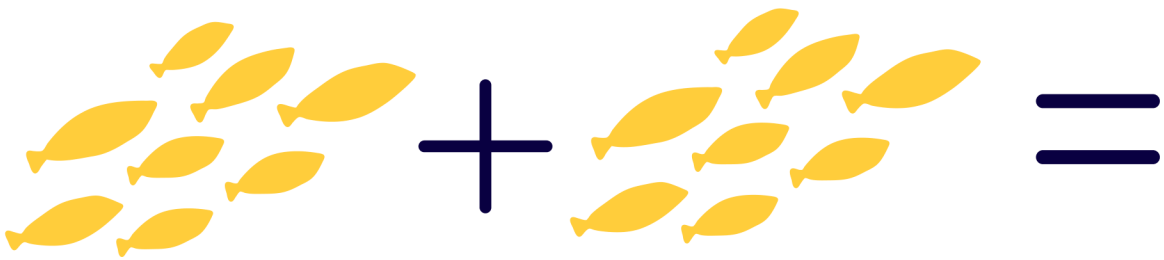

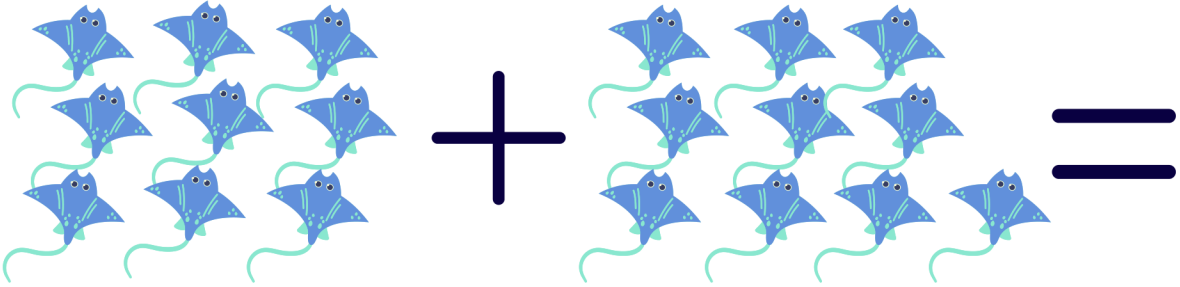

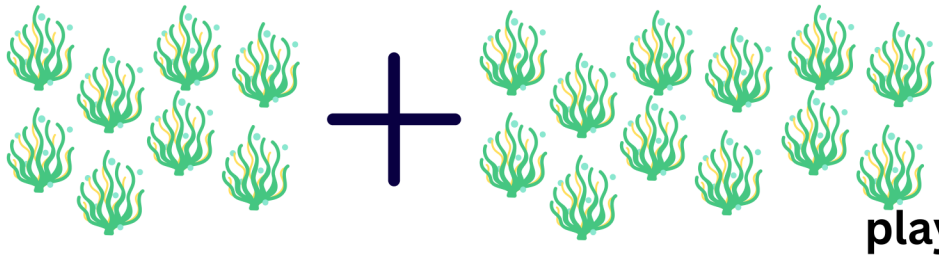

playfulllearningpath.com

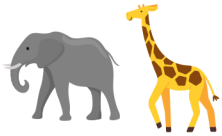

SAFARI ADDITION

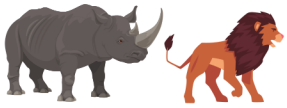

Name: _____ Date: _____

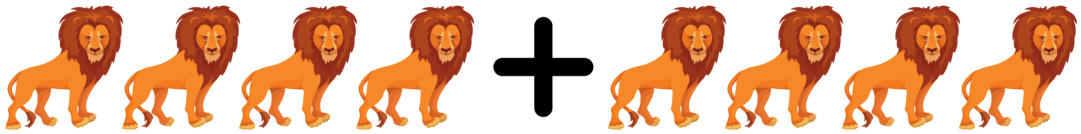

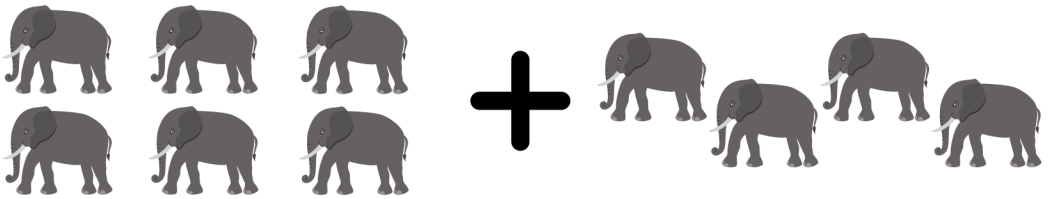

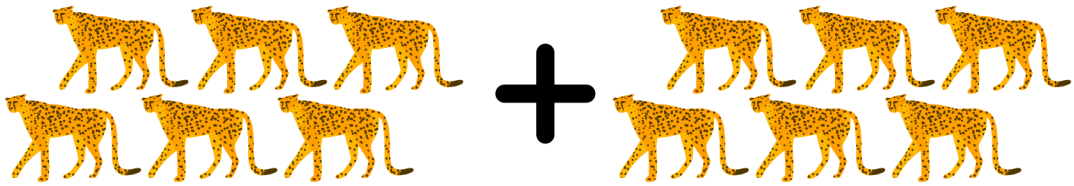

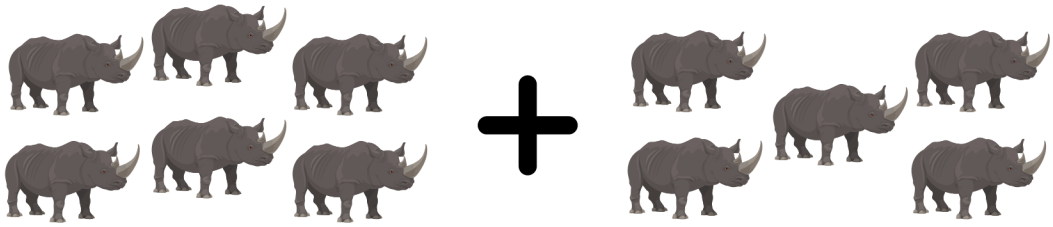

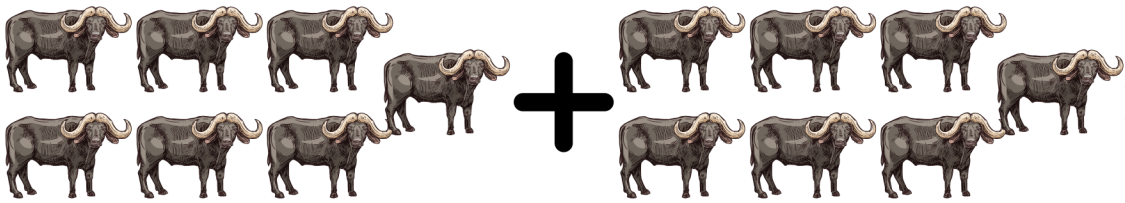

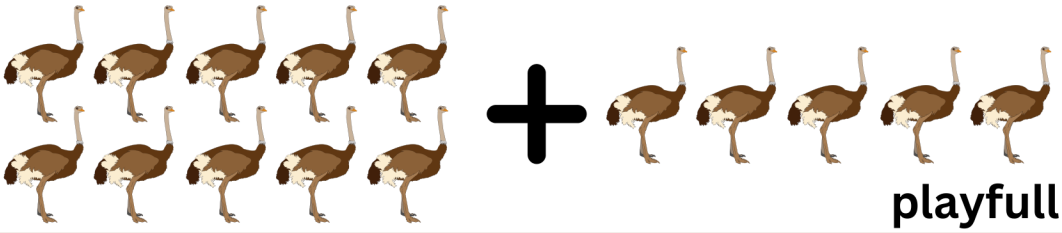

playfulllearningpath.com

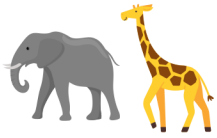

SAFARI ADDITION

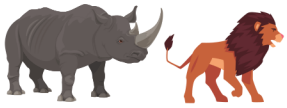

Name: _____ Date: _____

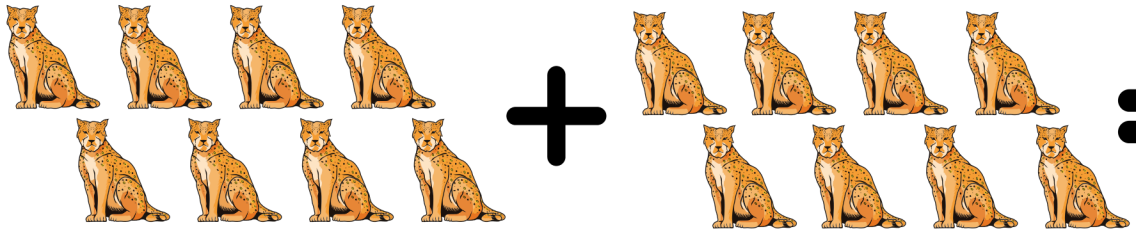

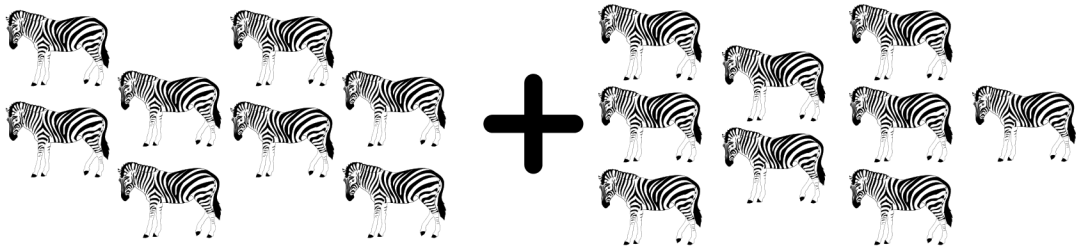

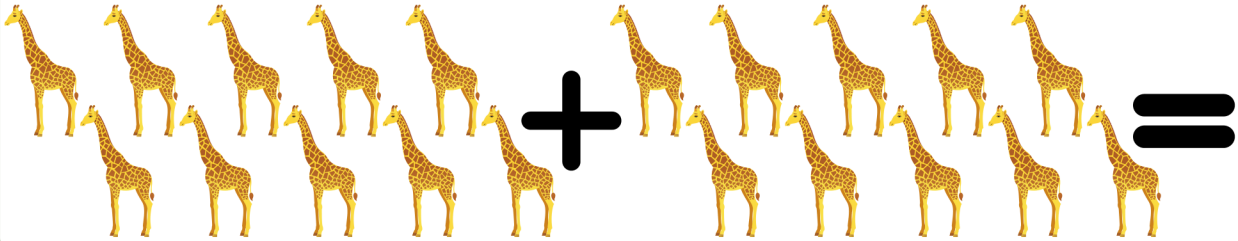

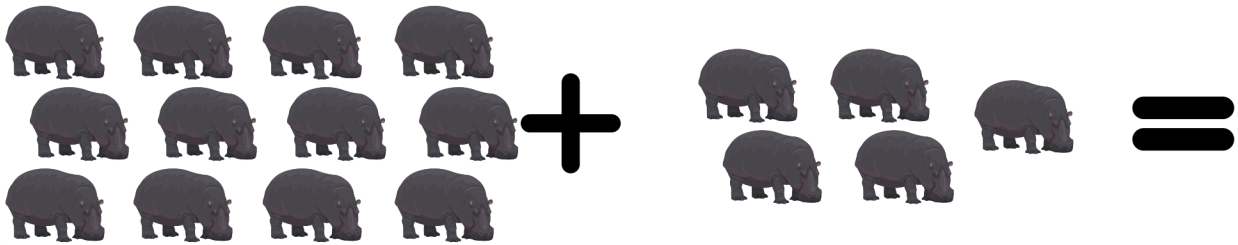

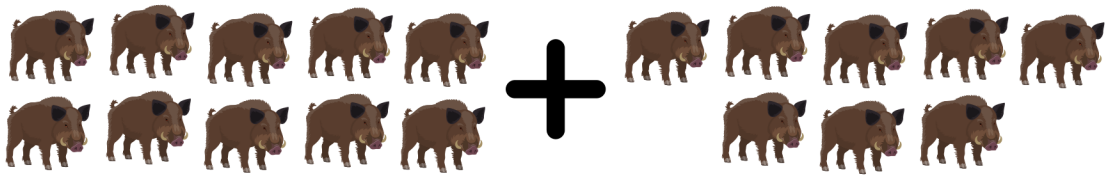

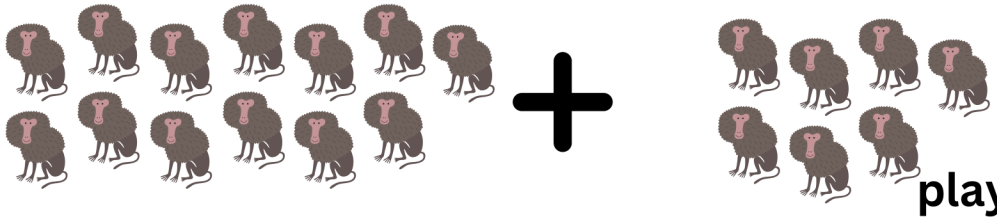

playfulllearningpath.com

Name: _____

Adding Using Picture

Count the objects, write the number of each and find the sum.

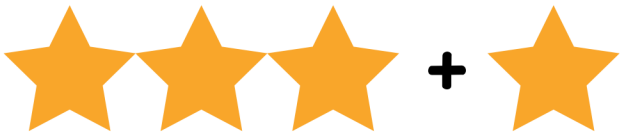

___ + ___ = ___

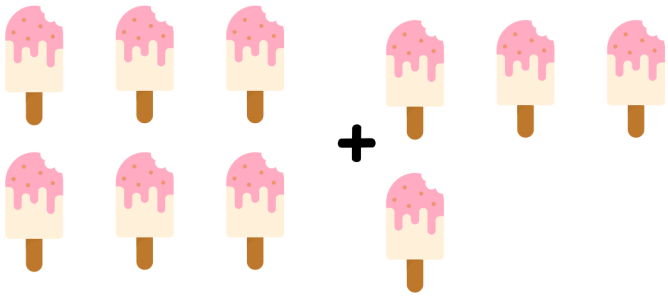

___ + ___ = ___

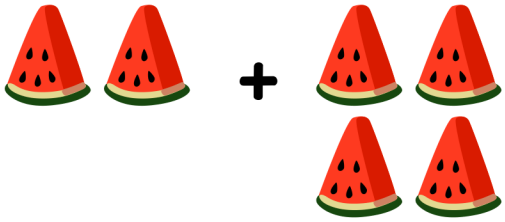

___ + ___ = ___

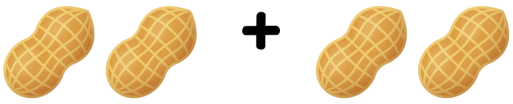

___ + ___ = ___

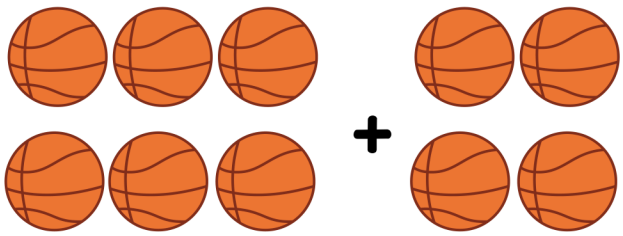

___ + ___ = ___

Nama : Tanggal :

PENJUMLAHAN 1-10

Perhatikan gambar di bawah ini, mari kita jumlahkan!

1.

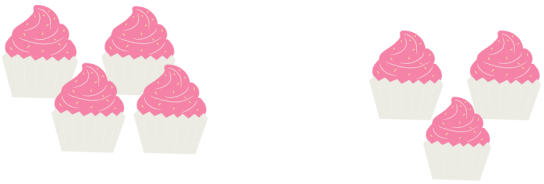

☐ + ☐ = ☐

2.

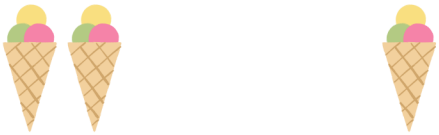

☐ + ☐ = ☐

3.

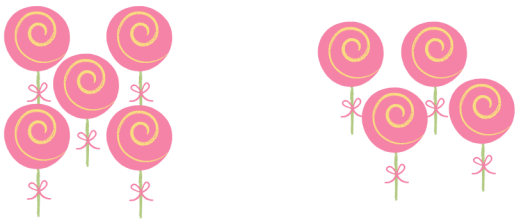

☐ + ☐ = ☐

4.

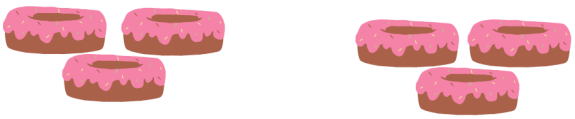

☐ + ☐ = ☐

Name:_____ Date:_____

SINGLE DIGIT DICE ADDITION

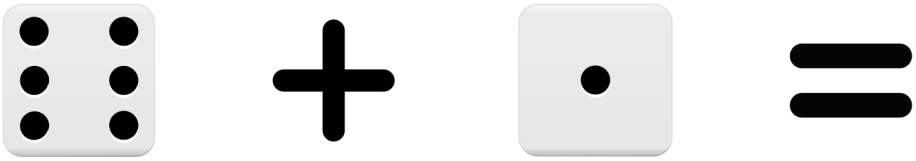

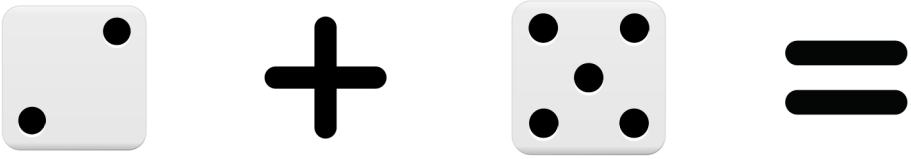

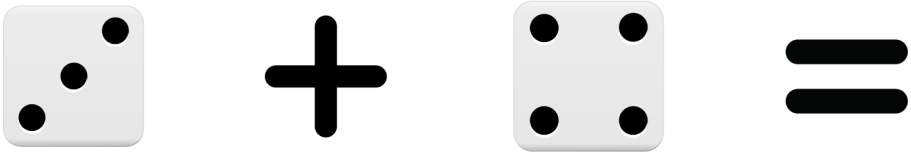

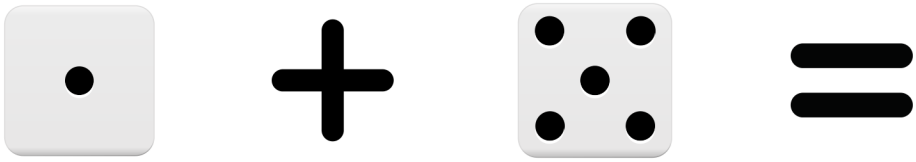

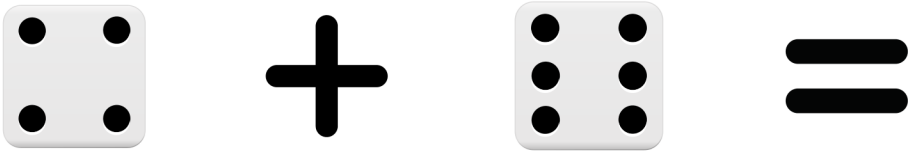

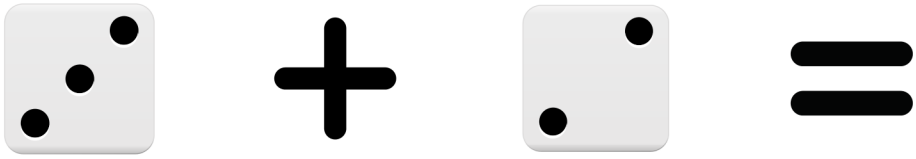

Name: _____

TIMED TEST

ADDITION VERSION 1

2+4=___	1+3=___	5+6=___
1+7=___	2+6=___	8+3=___
9+3=___	2+8=___	7+3=___
2+1=___	6+6=___	9+7=___
7+7=___	3+5=___	5+5=___
2+3=___	5+8=___	2+1=___
8+8=___	7+6=___	9+9=___

Date _____ Score: _____

playfulllearningpath.com

Name: _____

Class: _____ Date: _____

MATH DRILLS: ADDITION

6 + 3 = ___	4 + 5 = ___	2 + 3 = ___	7 + 1 = ___	0 + 8 = ___
9 + 2 = ___	6 + 6 = ___	3 + 4 = ___	7 + 8 = ___	1 + 5 = ___
4 + 0 = ___	5 + 3 = ___	7 + 7 = ___	4 + 9 = ___	2 + 6 = ___
4 + 7 = ___	6 + 9 = ___	6 + 3 = ___	8 + 9 = ___	4 + 2 = ___
3 + 3 = ___	6 + 4 = ___	8 + 6 = ___	7 + 3 = ___	9 + 9 = ___

Name: Date:

APPLE MATH

Finish the exercises and write the answer in the apple.

7+1=

1+2=

5+3=

6+2=

2+0=

3+4=

5+0=

3+1=

5+2=

9+0=

4+4=

3+4=

2+4=

5+5=

1+3=

3+1=

4+6=

3+4=

2+6=

3+3=

2+6=

Name: _____ Date: _____

SPOOKY ADDITION

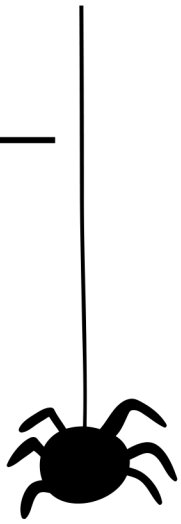

Directions: Add to find the sums

$$\begin{array}{r} 7 \\ +\ 2 \\ \hline \end{array} \qquad \begin{array}{r} 6 \\ +\ 5 \\ \hline \end{array} \qquad \begin{array}{r} 9 \\ +\ 3 \\ \hline \end{array} \qquad \begin{array}{r} 12 \\ +\ 3 \\ \hline \end{array}$$

$$\begin{array}{r} 10 \\ +\ 10 \\ \hline \end{array} \qquad \begin{array}{r} 10 \\ +\ 3 \\ \hline \end{array} \qquad \begin{array}{r} 8 \\ +\ 1 \\ \hline \end{array} \qquad \begin{array}{r} 4 \\ +\ 7 \\ \hline \end{array}$$

$$\begin{array}{r} 8 \\ +\ 2 \\ \hline \end{array} \qquad \begin{array}{r} 9 \\ +\ 5 \\ \hline \end{array} \qquad \begin{array}{r} 2 \\ +\ 7 \\ \hline \end{array}$$

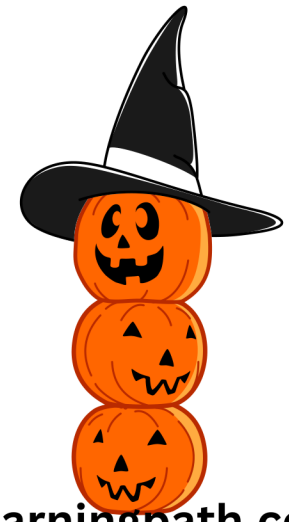

Missing Addends

Name: _____

Direction: Write the correct number in the box to make the number sentence true.

___ + 5 = 8

5 + ___ = 9

___ + 5 = 7

4 + ___ = 8

6 + ___= 9

___ + 8 = 12

___ + 3 = 5

6 +___ = 8

8 + ___ = 8

___ + 5 = 10

___ + 4 = 9

___ + 6 = 11

3 + ___ = 7

___ + 4 = 6

___ + 5 = 12

___ + 7 = 8

playfulllearningpath.com

Name: _____

TIMED TEST

ADDITION VERSION 2

2+4=___	1+3=___	1+7=___
5+6=___	2+6=___	8+8=___
2+8=___	9+3=___	3+5=___
2+1=___	6+6=___	9+7=___
7+7=___	9+9=___	2+3=___
5+5=___	5+8=___	7+6=___
8+3=___	7+3=___	2+1=___

Date _____ Score: _____

playfulllearningpath.com